REVIEW (the properties of 3D shapes)

A. FILL IN THE TABLES

Shape	Name of the shape	Flat Faces (don't count the curved faces)	Edges	Vertices
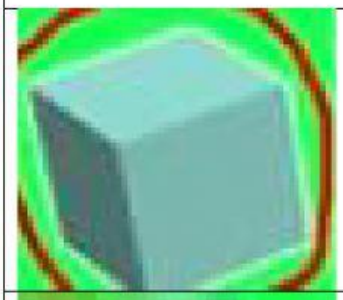	cube			
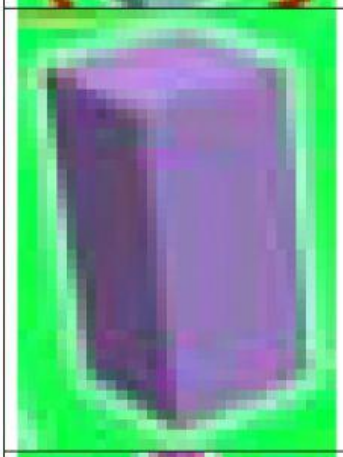	Rectangular prism			
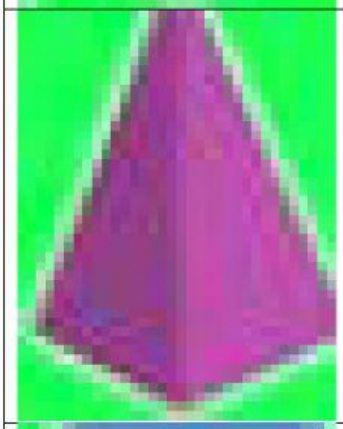	Square based pyramid			
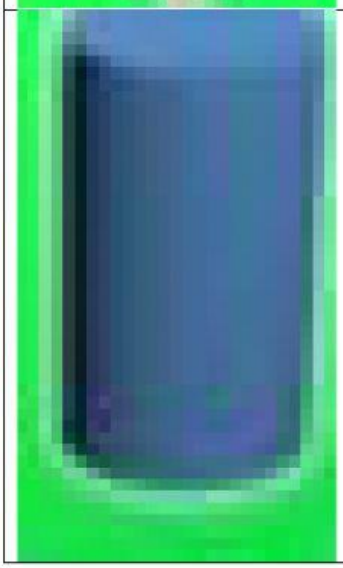	cylinder			

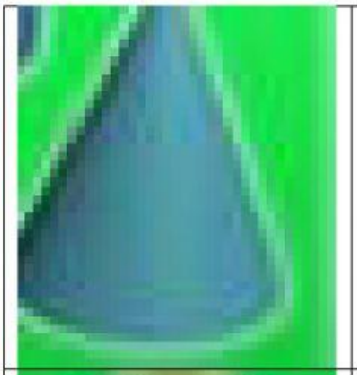	cone			
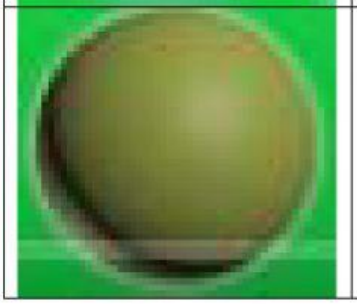	sphere			

B. ANSWER THESE QUESTIONS

1. This shape has 2 flat faces_____
2. This shape has 0 faces, 0 vertices, 0 edges _____
3. This shape has 1 flat face and 1 vertices _____
4. This shape has 6 faces _____ and _____
5. This shape has 8 edges _____