Name: _____ Year 1 Bijak

Tuesday 15th February 2022

Chapter 4 – Subtraction within 10

Topic: Subtracting with number bonds

1. Fill in the number bond.
   Then, complete the subtraction sentence.

(a)

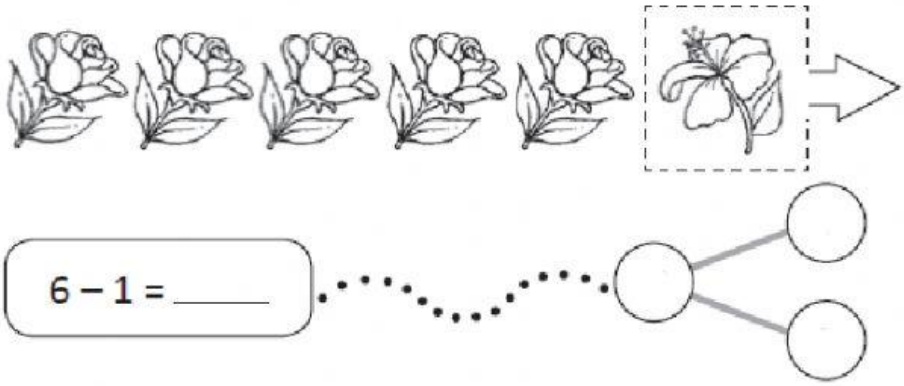

(b)

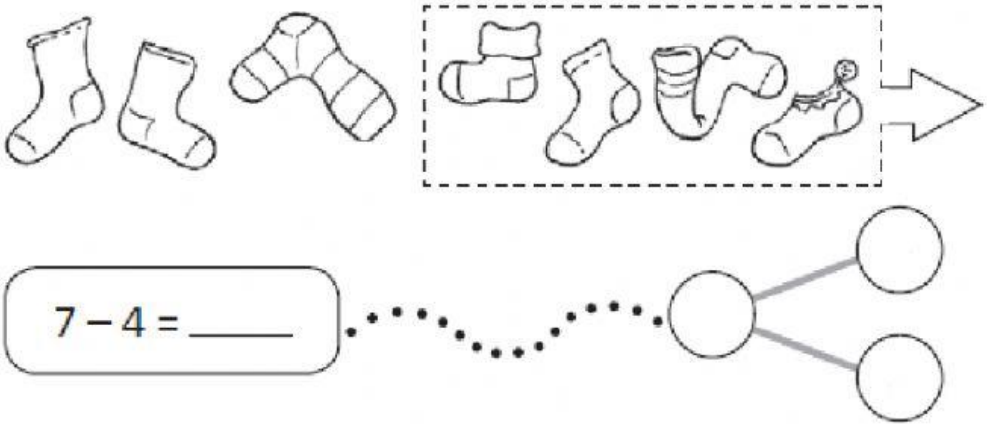

LIVEWORKSHEETS

(c)

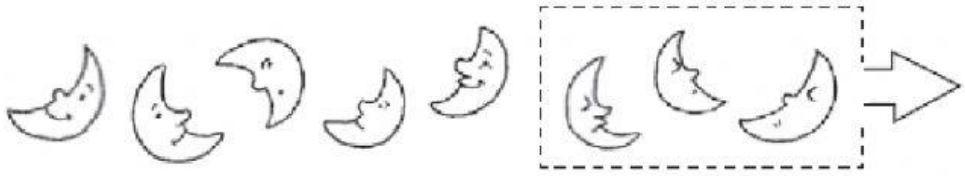

8 – 3 = _____

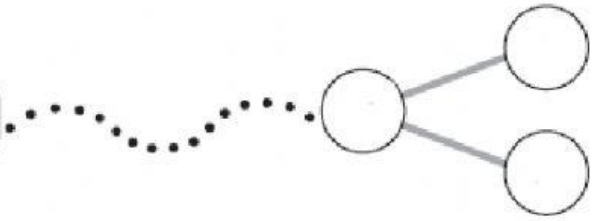

(d)

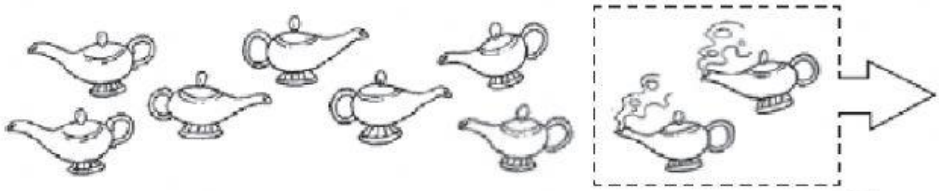

9 – 2 = _____

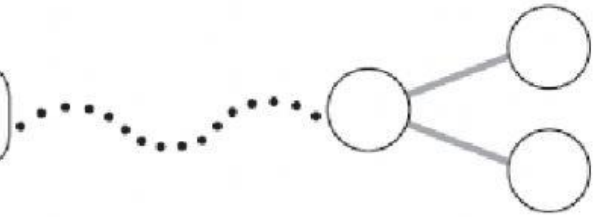

(e)

10 – 3 = _____

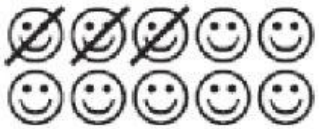

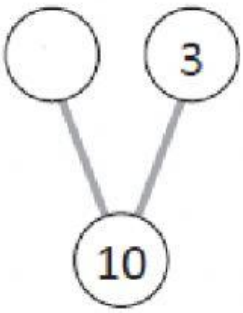

LIVEWORKSHEETS