Quadrilaterals

1) Match.

Square	Rectangle	Parallelogram	Rhombus	Trapezoid
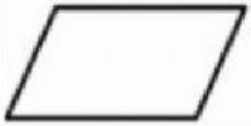	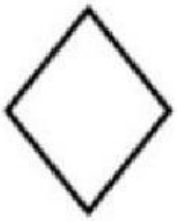	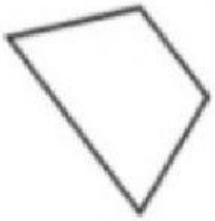	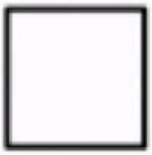	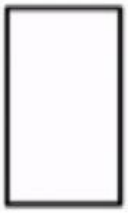

2) Match the quadrilateral to the sentence.

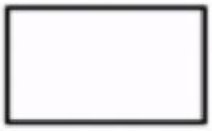

1 pair of parallel sides.

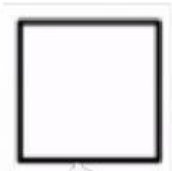

4 right angles and all sides are the same length.

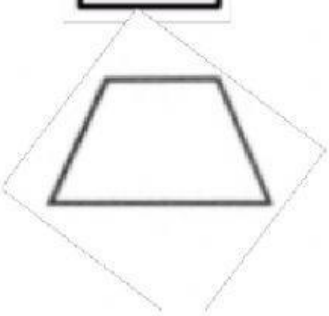

4 right angles and 2 pairs of equal sides.

3) Complete the table.

Characteristics	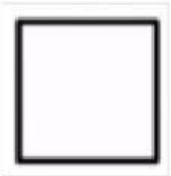 Square	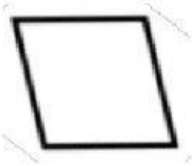 Rhombus	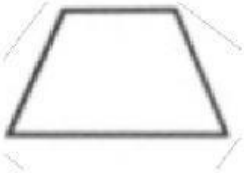 Trapezoid
Number of pairs of parallel sides.			
Number of pairs of equal sides.			
Number of right angles.			

LIVEWORKSHEETS

4) Answer.

Gary draws a shape that has 2 pairs of parallel lines, but not all the sides are the same length.

What could Gary's shape be and why?

_____

LIVEWORKSHEETS