Mathematics

2D Shapes

Sorting Shapes

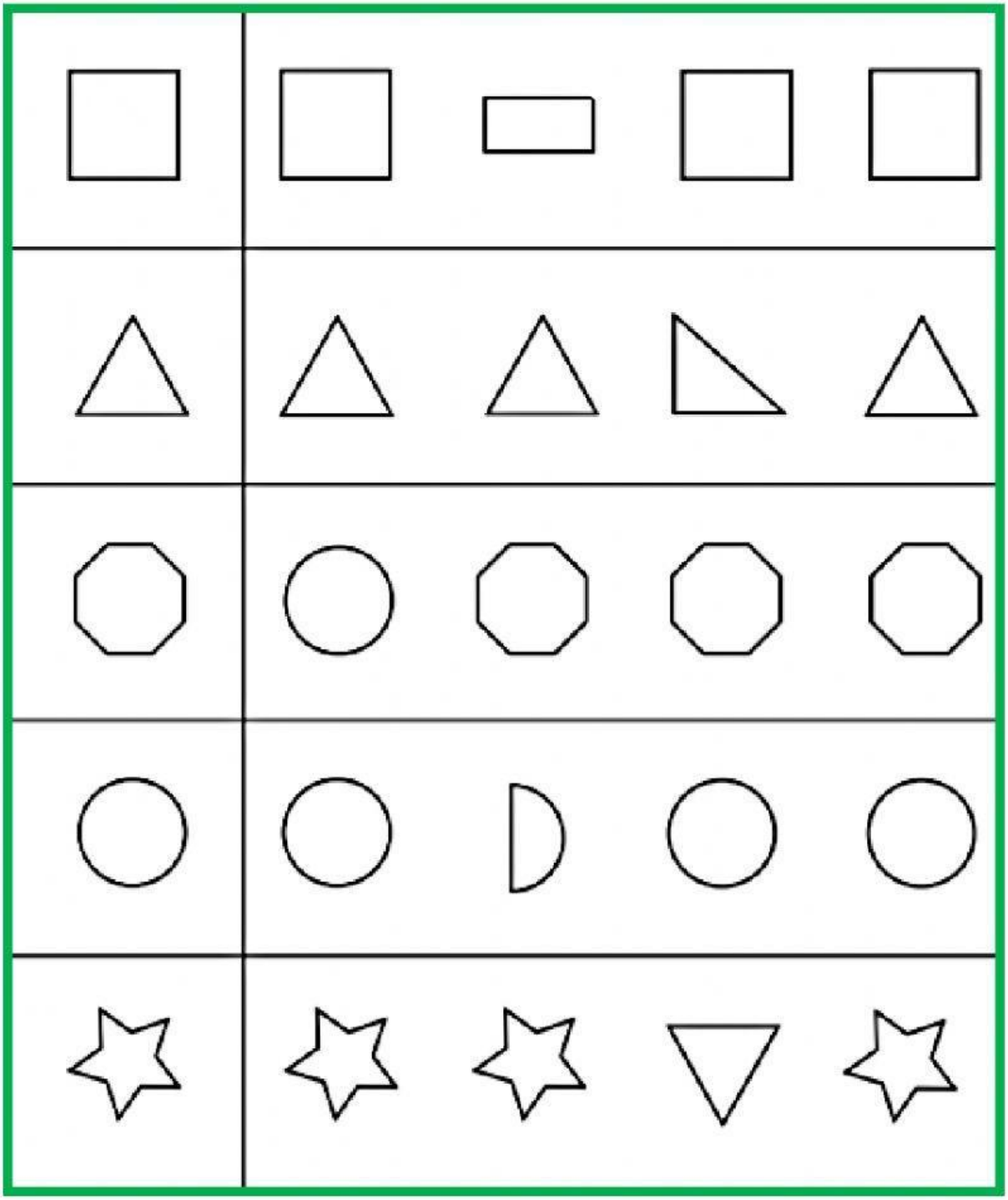

A. Select the shape that is **different**.

LIVEWORKSHEETS

B. Select the shapes which are **alike or similar**.

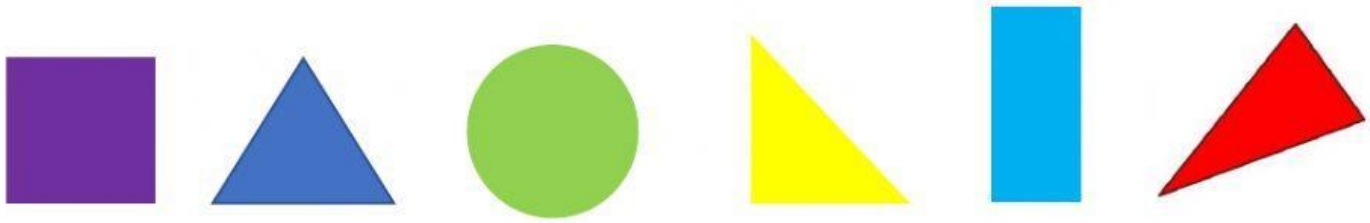

C. Sort the shapes by their properties.

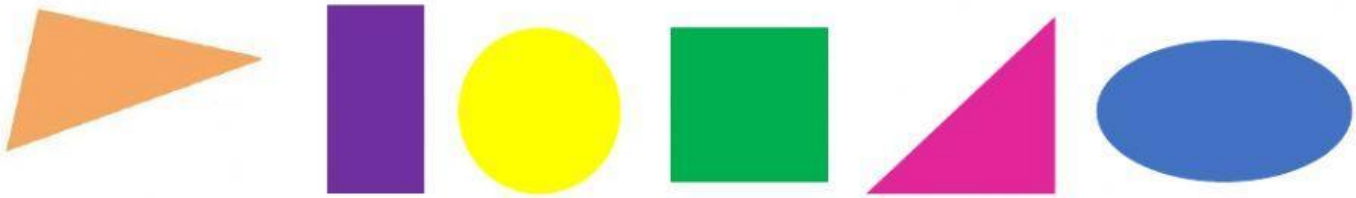

3 sides and 3 corners		4 sides and 4 corners	

1 curved side and no corners	

LIVEWORKSHEETS