Instructions: **First**, drag the names of the 3D shapes under their pictures to match them.

Second, say whether the shapes can roll, stack or slide by clicking the word 'yes' or 'no.'

3D shapes	Roll	Stack	Slide
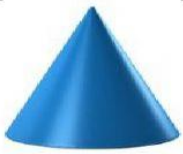			
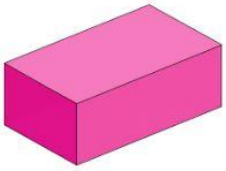			
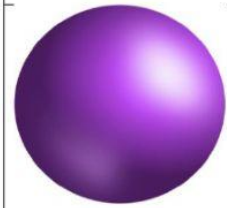			
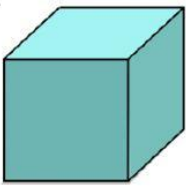			
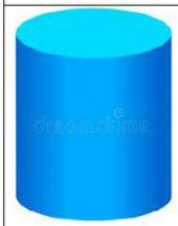			

cube cone cylinder cuboid sphere

LIVEWORKSHEETS