Cambridge Assessment International Education
Cambridge International School

Cambridge Primary Programme

CAMBRIDGE PRIMARY MATHEMATICS 1

ESTIMATE – COUNT - COMPARING

Name: _____ Date: _____ Class: _____

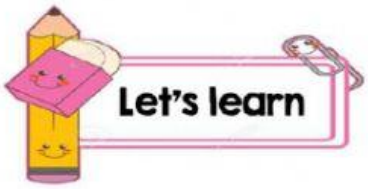

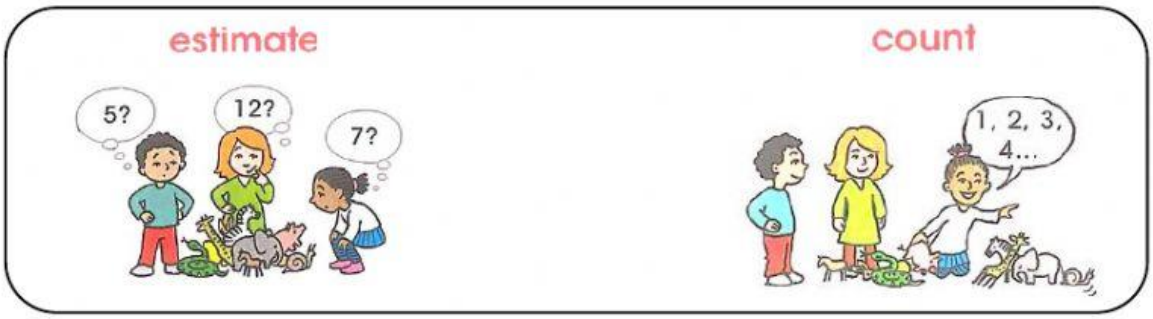

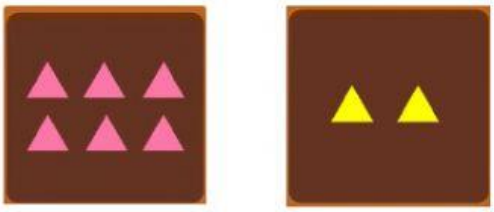

more fewer

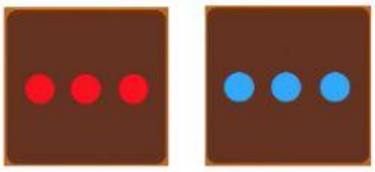

equal/same

LIVEWORKSHEETS

Let's practice

1.

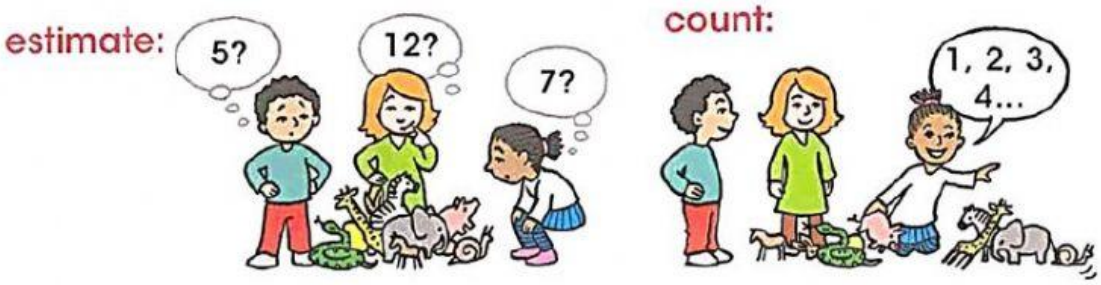

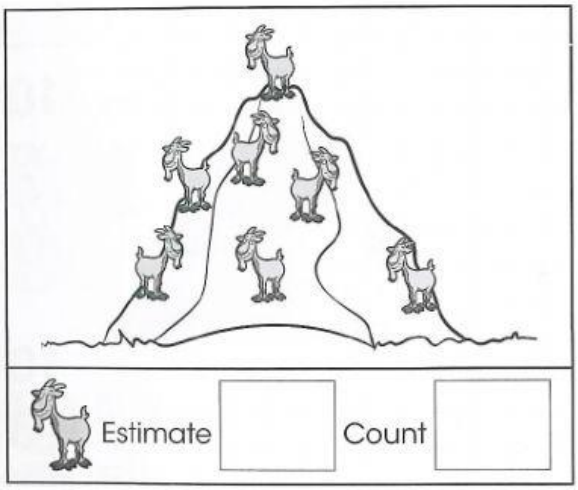

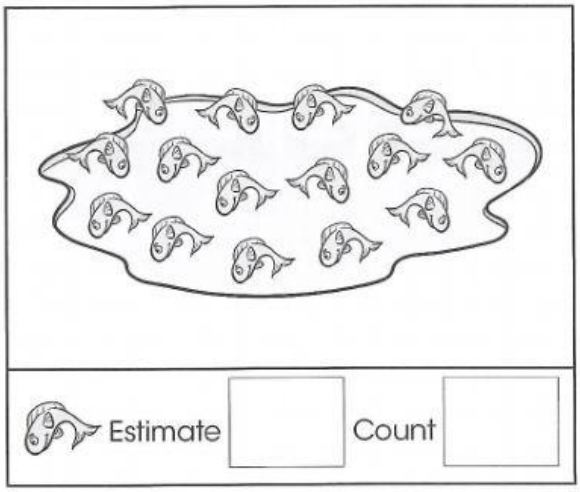

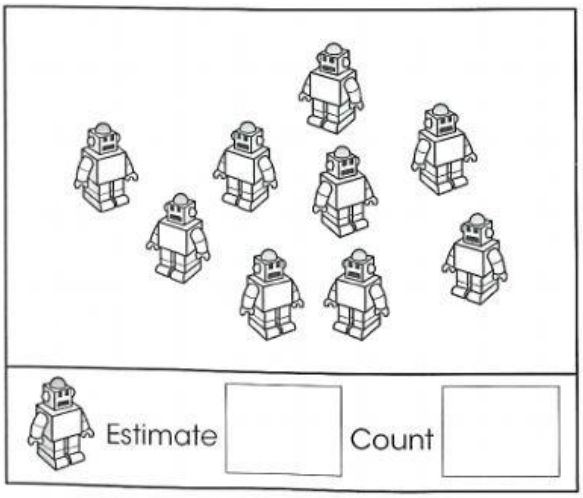

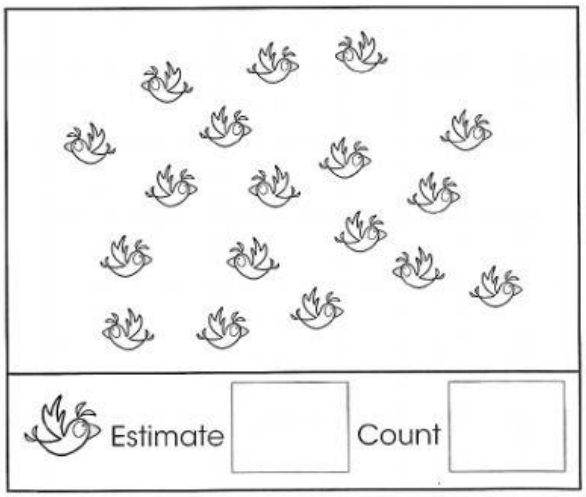

Estimate and count. Then fill in the blank.

LIVEWORKSHEETS

2. Read and tick (✓) the box.

a.

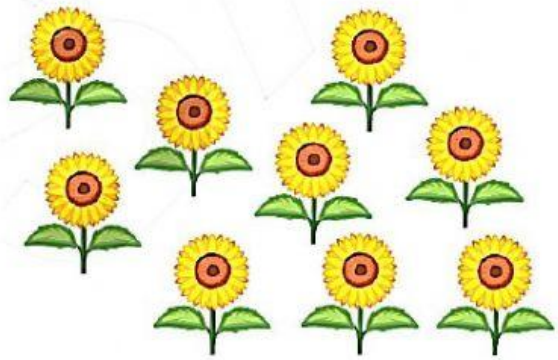

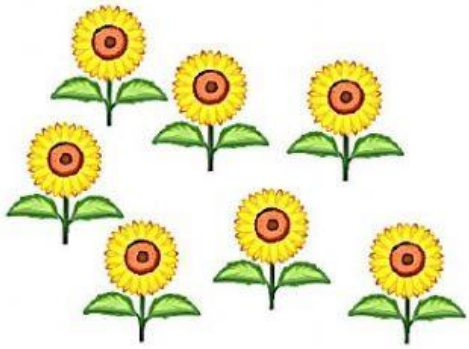

Tick (✓) the group that has FEWER flowers.

b.

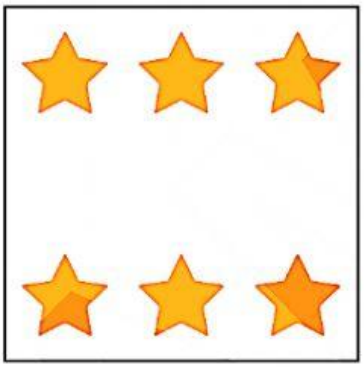

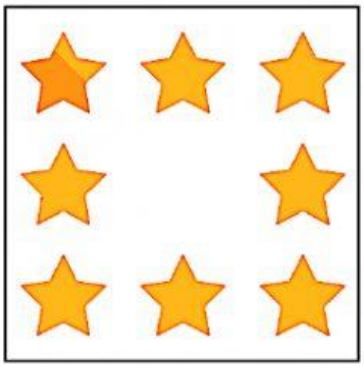

Tick (✓) the group that has MORE stars.

c.

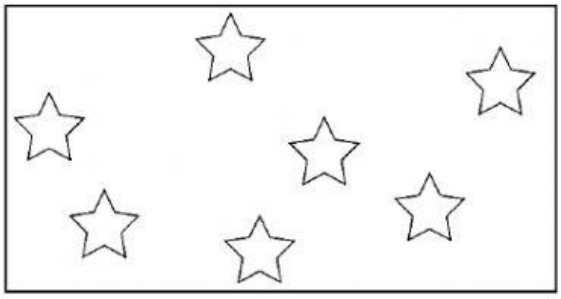

Tick (✓) the groups that have the SAME number of objects.

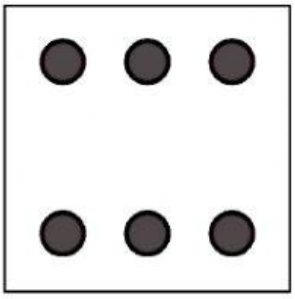

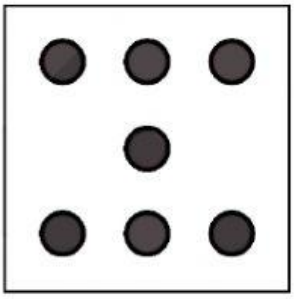

LIVEWORKSHEETS

3.

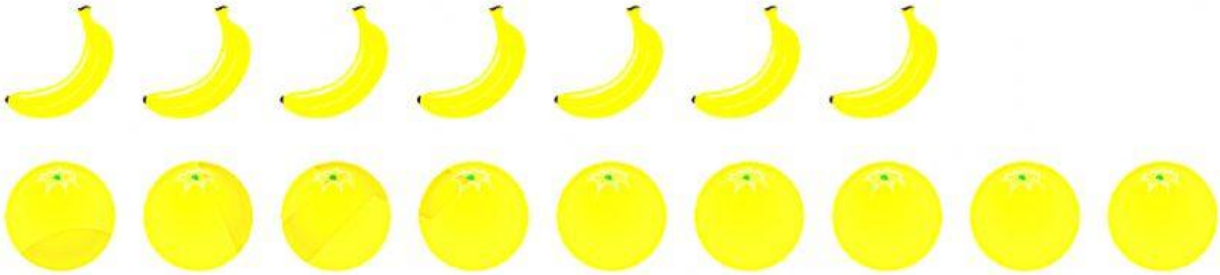

Complete the sentences.

There are _____ .

There are _____ .

There are more _____ than _____,

so there are fewer _____ than _____.

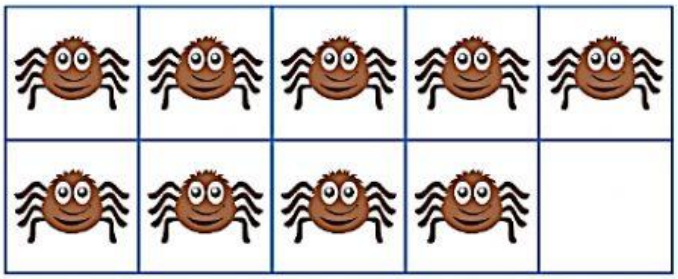

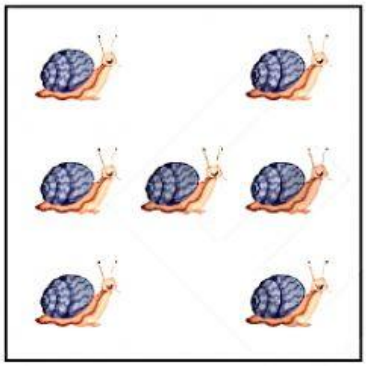

There are _____ .

There are _____ .

There are _____ than .

There are _____ than .

LIVEWORKSHEETS