NUMBER FACTS OF 10

Write in the missing numbers to complete each number sentence.

1.

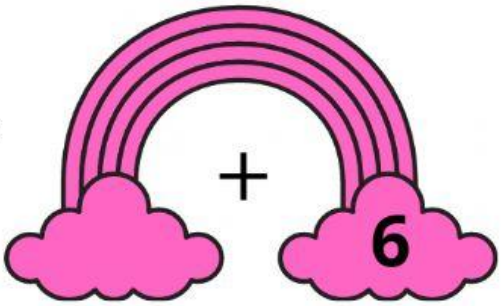

[ ] + [6] = [10]

2.

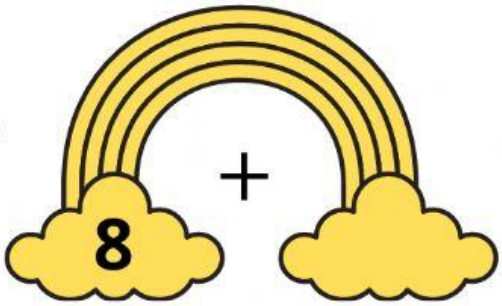

[8] + [ ] = [10]

3.

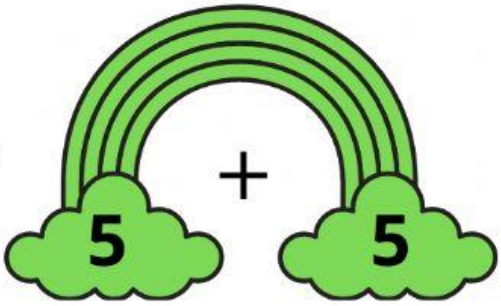

[5] + [5] = [ ]

4.

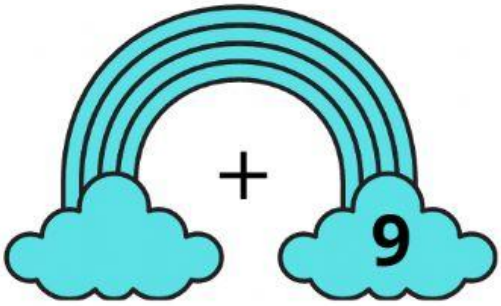

[ ] + [9] = [10]

5.

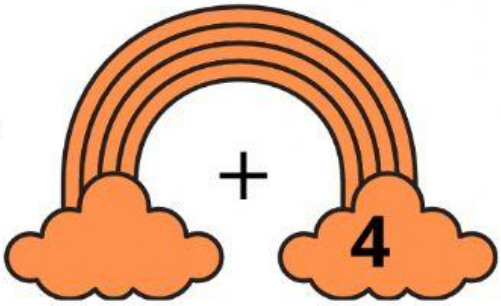

[ ] + [4] = [10]

6.

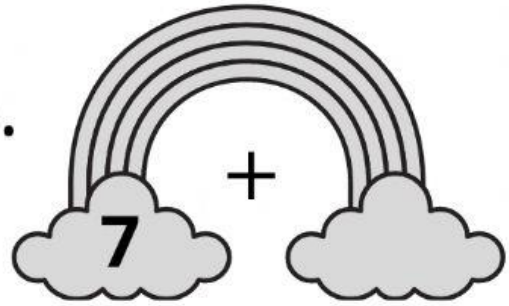

[7] + [ ] = [10]

created by: Alicia Charles

LIVEWORKSHEETS