# Le forme degli oggetti

Osserva dapprima queste forme e scrivi poi sotto a ogni oggetto raffigurato in basso il nome corrispondente alla forma a cui assomiglia di più.

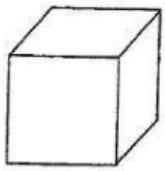

cubo

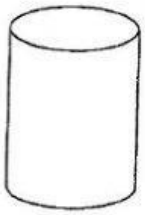

cilindro

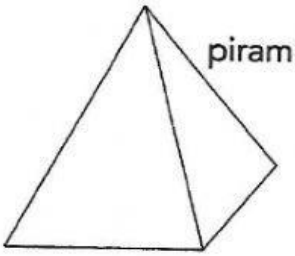

piramide

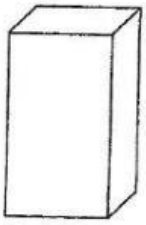

parallelepipedo

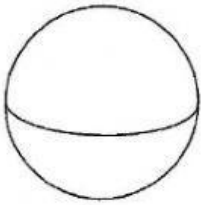

sfera

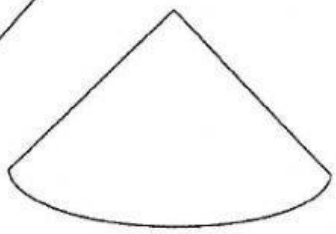

cono

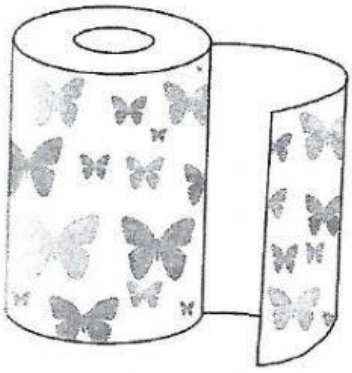

.....

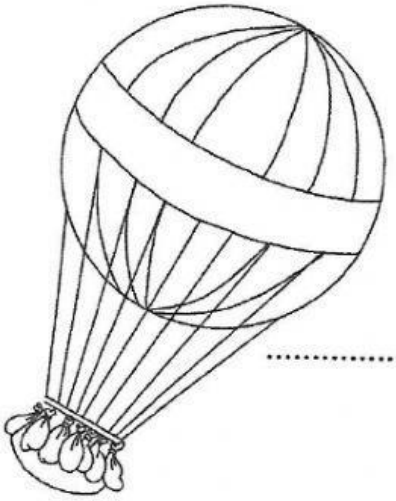

.....

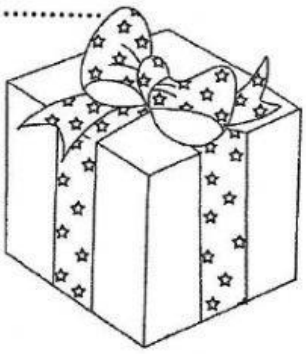

.....

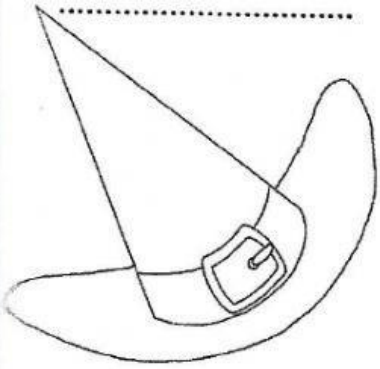

.....

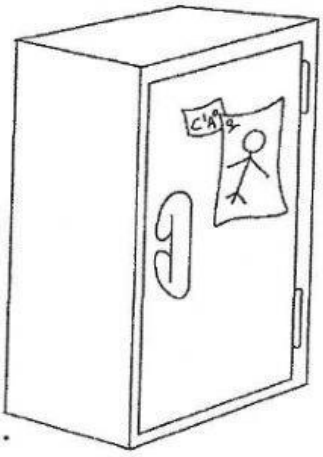

.....

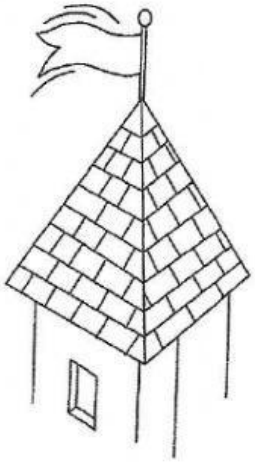

.....