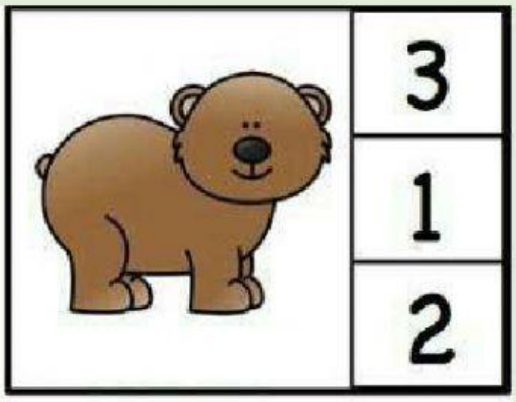

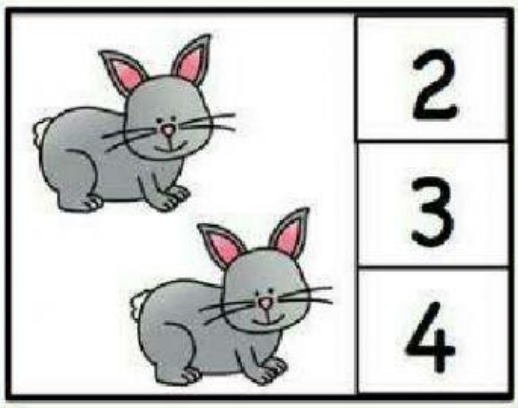

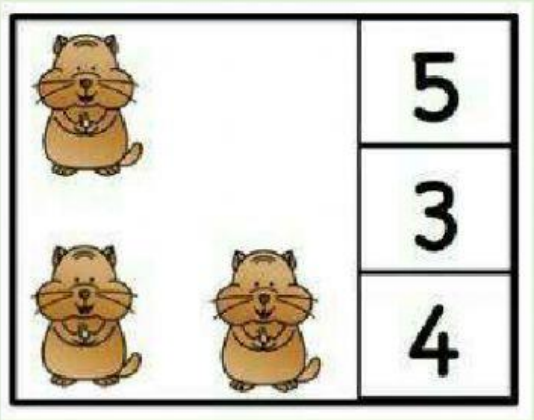

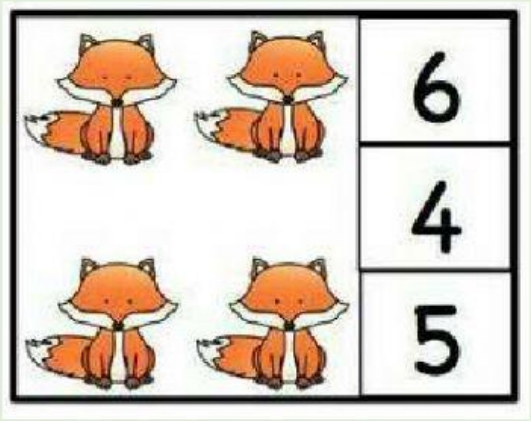

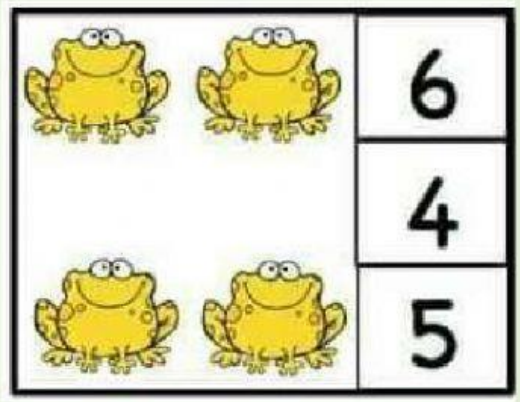

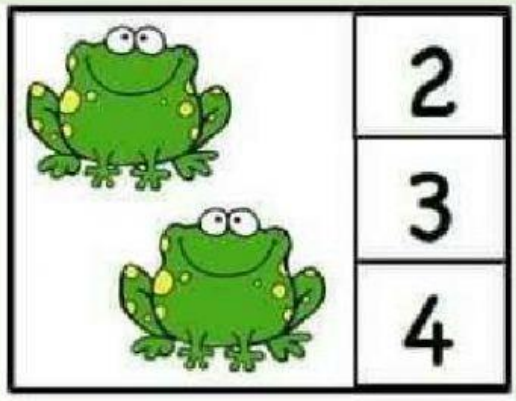

Համրենք եւ նշանակենք յարմար թիւը:

LIVEWORKSHEETS