Types of Epithelium Tissues

(Identify the diagram and write the appropriate name of epithelium tissue)

Appearance of Epithelium tissue	Name of Epithelium Tissue
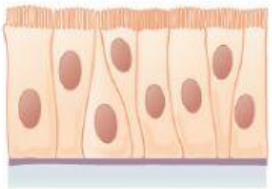	
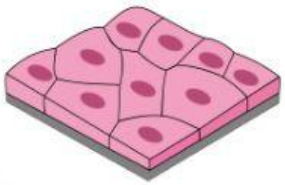	
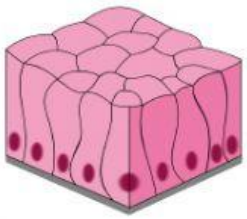	
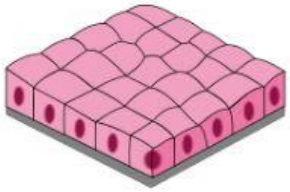	
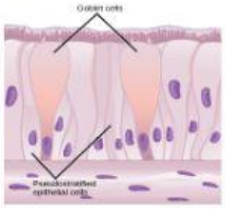	
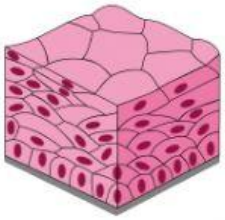	

Squamous epithelium | **Stratified epithelium** | **Glandular epithelium**

Columnar epithelium | **Ciliated epithelium** | **Cuboidal epithelium**

LIVEWORKSHEETS