Выбери яблоки со значением 4

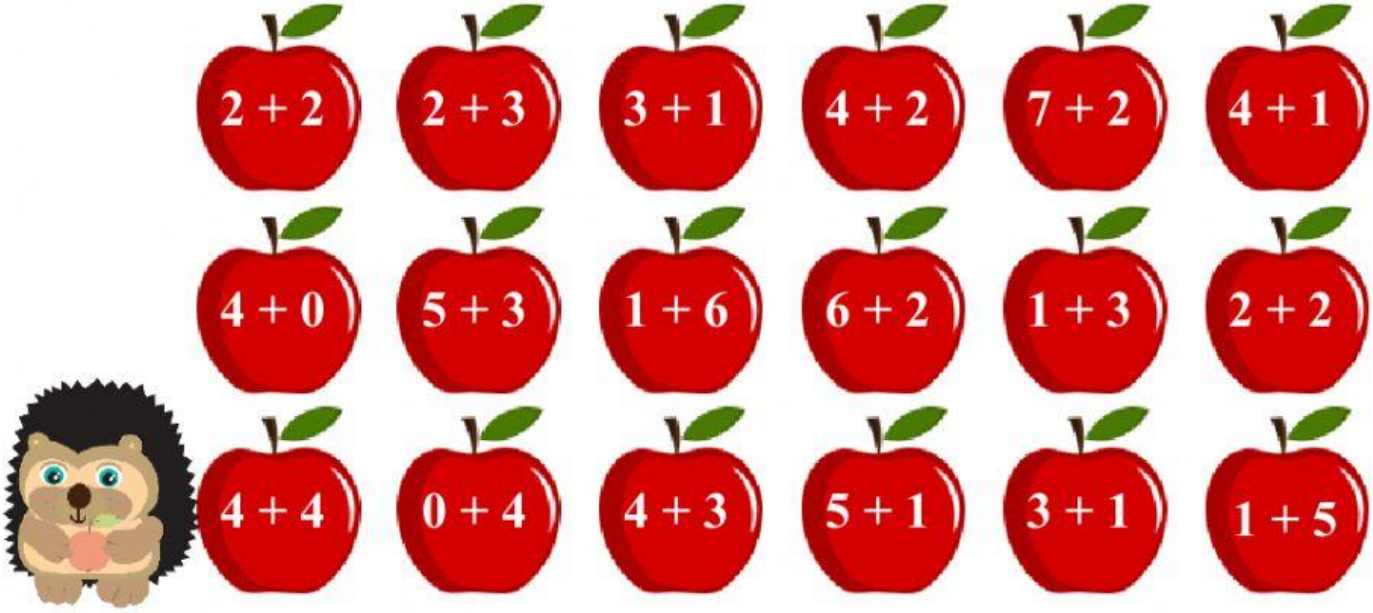

Запиши состав числа 4

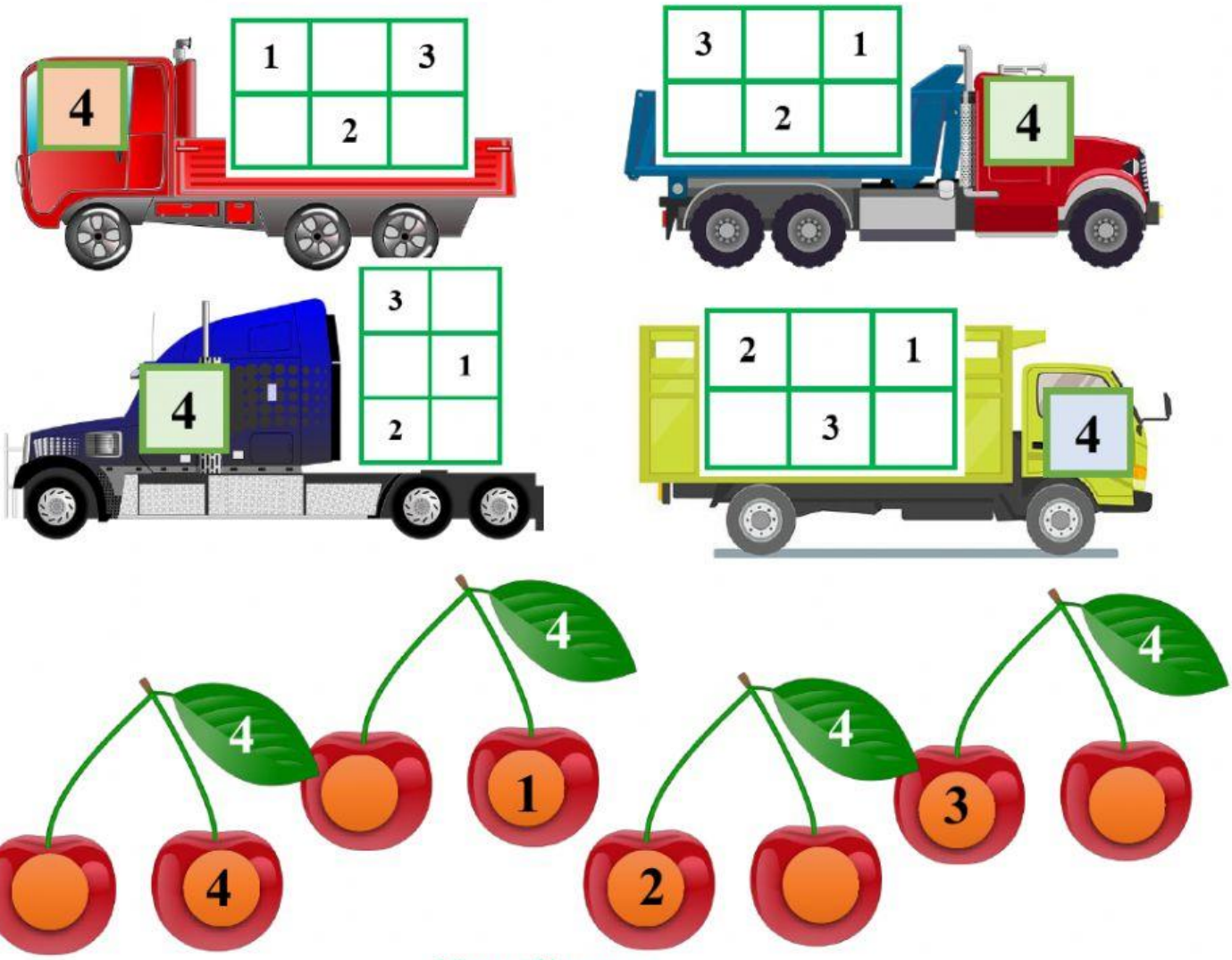

Novatika.org

LIVEWORKSHEETS