Match the following 3D shapes with their names.

1. 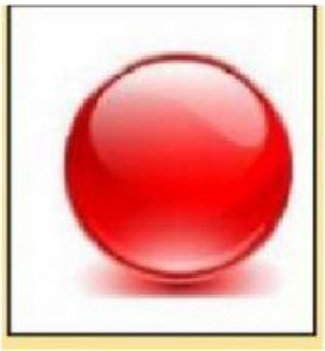

2. 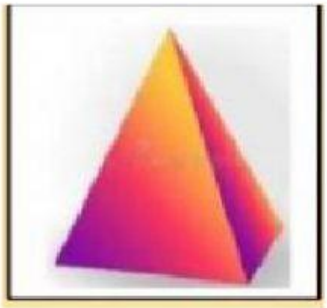

3. 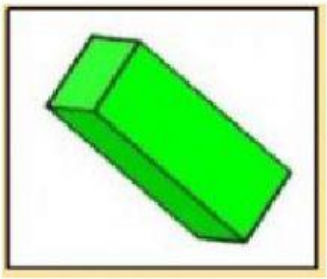

4. 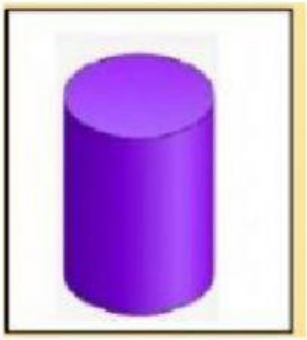

5. 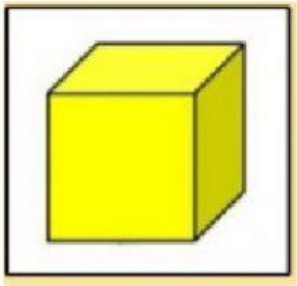

cuboid

cylinder

sphere

cube

pyramid

LIVEWORKSHEETS

3D shapes properties

3D Shape / Object		Faces	Edges	Vertices
Cube	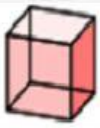			
Sphere	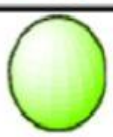			
Cone	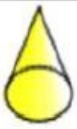			
Cylinder	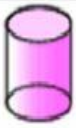			

LIVEWORKSHEETS