Estimate the length of the object and check it with a ruler.

`1. 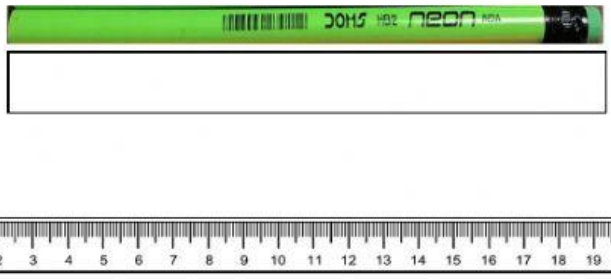	Guess: _____ cm Actual: _____ cm
2. 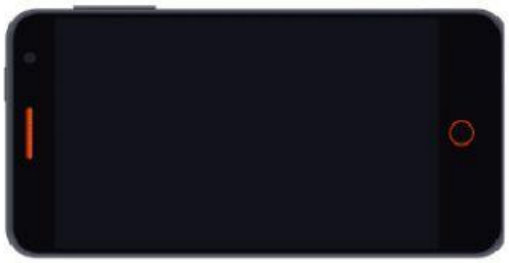	Guess: _____ cm Actual: _____ cm
3. 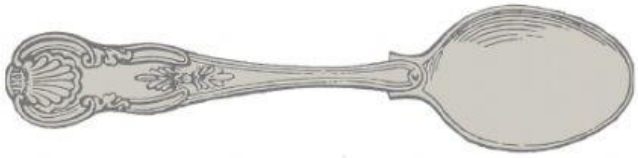	Guess: _____ cm Actual: _____ cm