Making Pictograms

PICTOGRAMS

Part 4

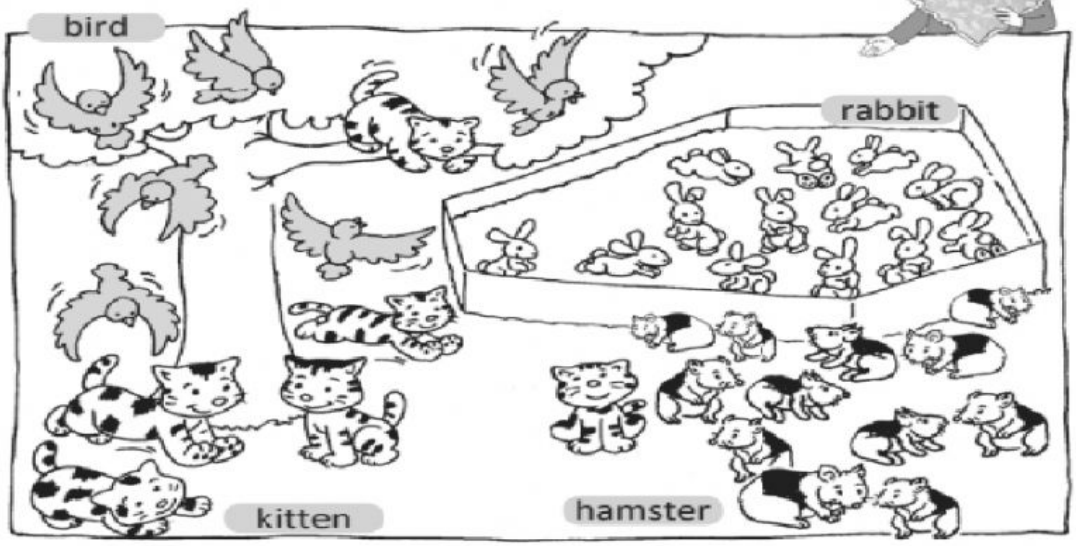

Sarah loves animals. She helps out an animal shelter on weekends. Below is a picture of the animals at the shelter.

A) Choose the correct answer to complete the table below.

Animal	Number of Animals
Kitten	
Bird	
Rabbit	
Hamster	

LIVEWORKSHEETS

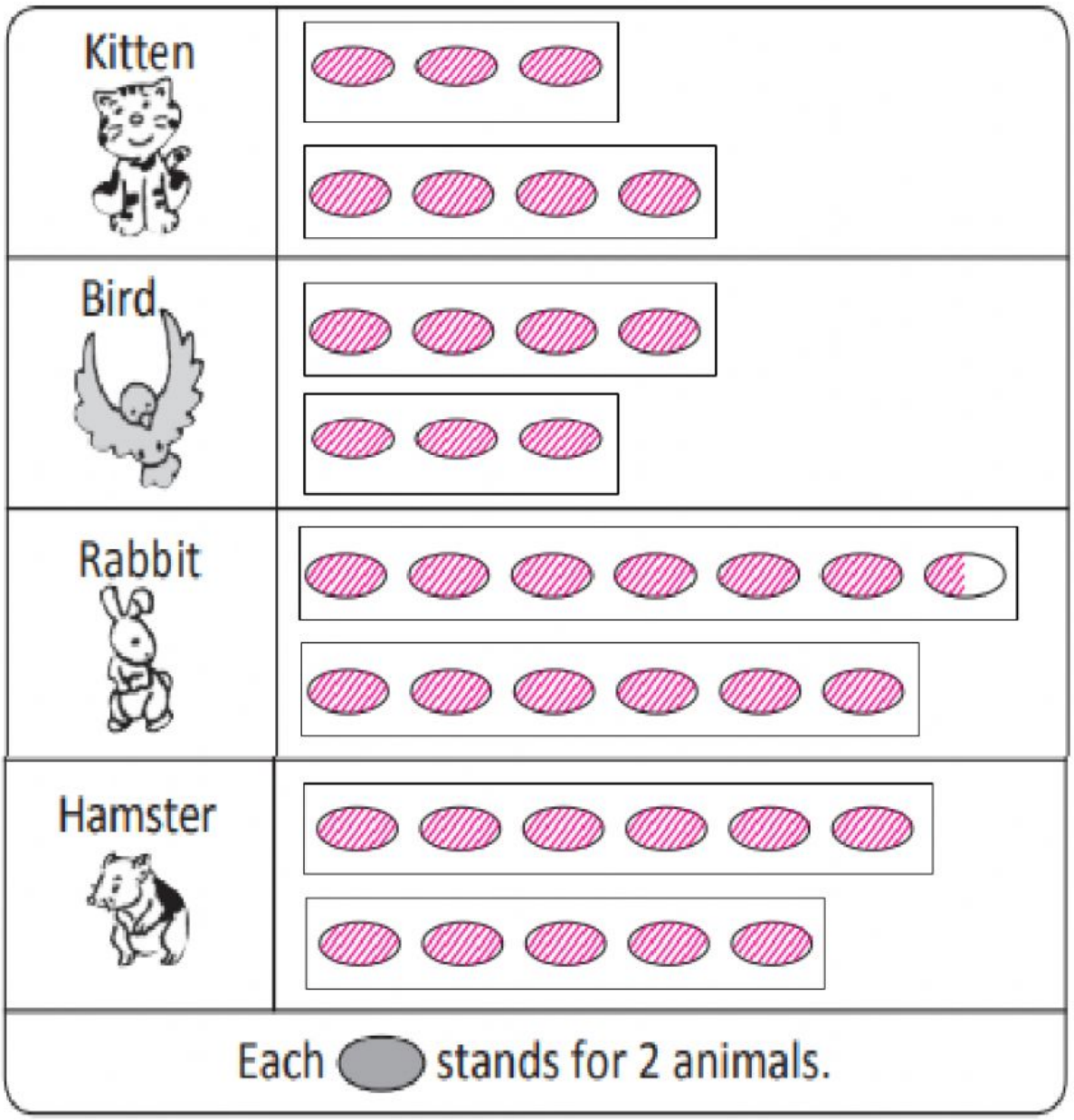

B) In the pictogram below, show the number of animals at the shelter.

Choose and click the correct answer.

Animals at the Shelter

LIVEWORKSHEETS