

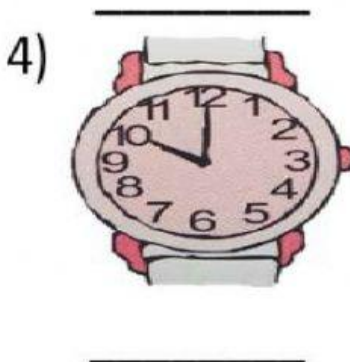




Subject: Mathematics page 103 (Grade 2)

Name: _____ Class: _____ No: _____

Exercise: What time is it?
Write the time under the watch.



GOOD LUCK!