Find the right angles in each figure.

(a)

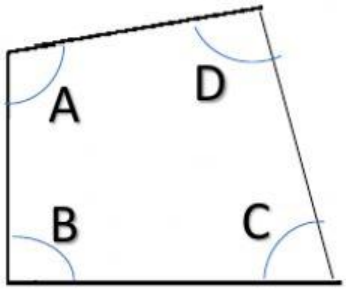

∠

(b)

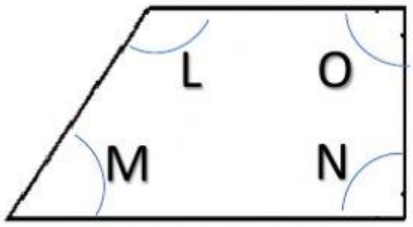

∠ ∠

(c)

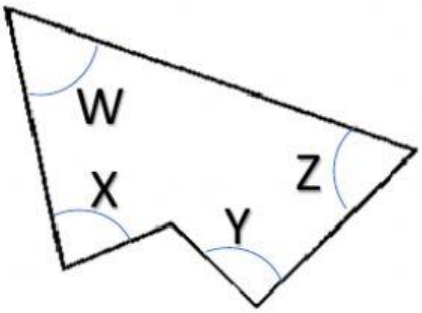

∠

(d)

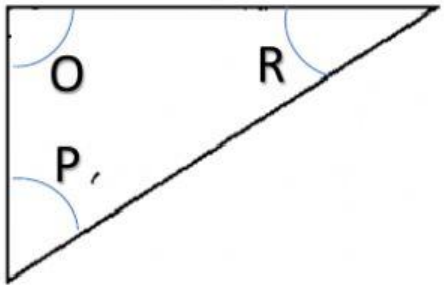

∠

(e)

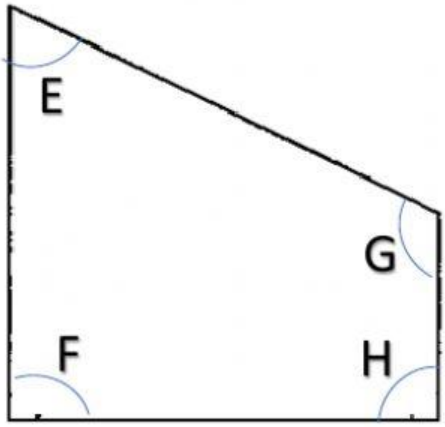

∠ ∠

(f)

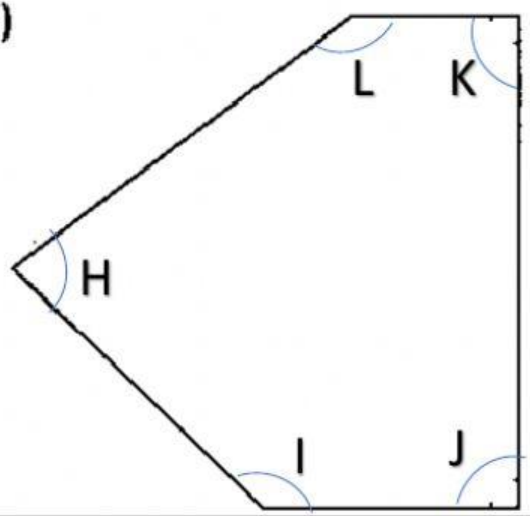

∠ ∠

LIVEWORKSHEETS