LIFE INTERNATIONAL SCHOOL

Science

Grade 1

Name: _____ Teacher: _____

A. Matching type. Identify the name of each soil layer in the picture.

Soil Layers on Earth

1.

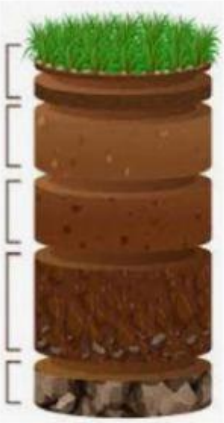

Label (ubicar los nombres en el lugar correspondiente)

Bedrock

Subsoil

Organic layer

Top soil

Parent Material

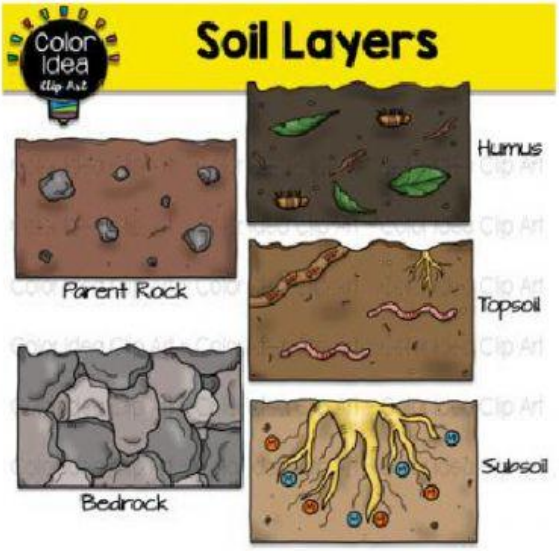

B. Arrange the picture in order from Humus to Bedrock by placing from number 1 – 5 in thepicture.

LIVEWORKSHEETS

C. Identify the following picture whether it's good for soil or not.

	GOOD FOR SOIL	BAD FOR SOIL
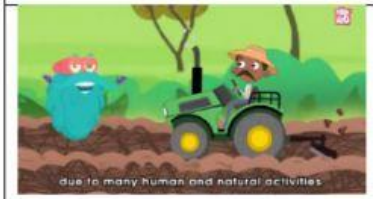		
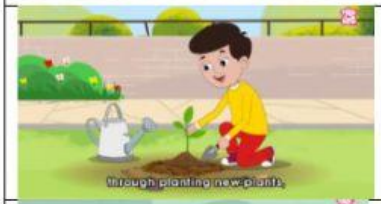		
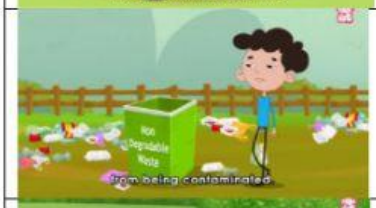		
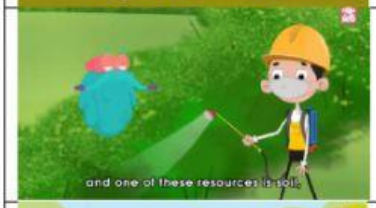		
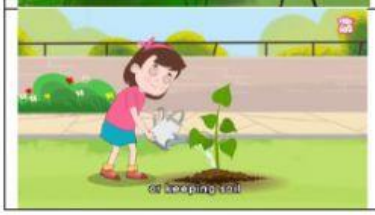		

Job well done, Grade 1

Jesus Loves You

LIVEWORKSHEETS