Practice 5 Solids and Three-Dimensional Figures

1. (a) Write down the number of each solid used in the figures.

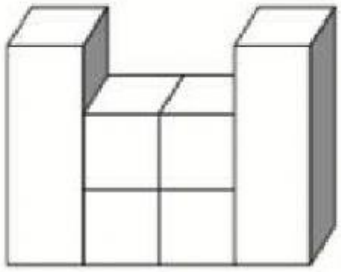

A

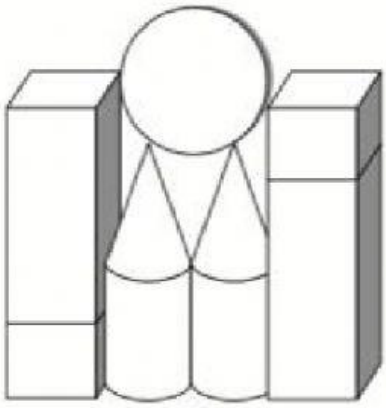

B

Solid	A	B
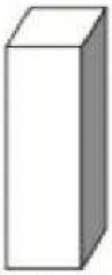 cuboid	2	2
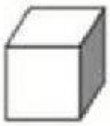 cube	4	2
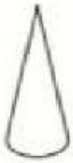 cone	0	2
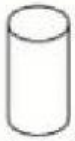 cylinder	0	2
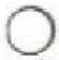 sphere	0	1

LIVEWORKSHEETS

(b)

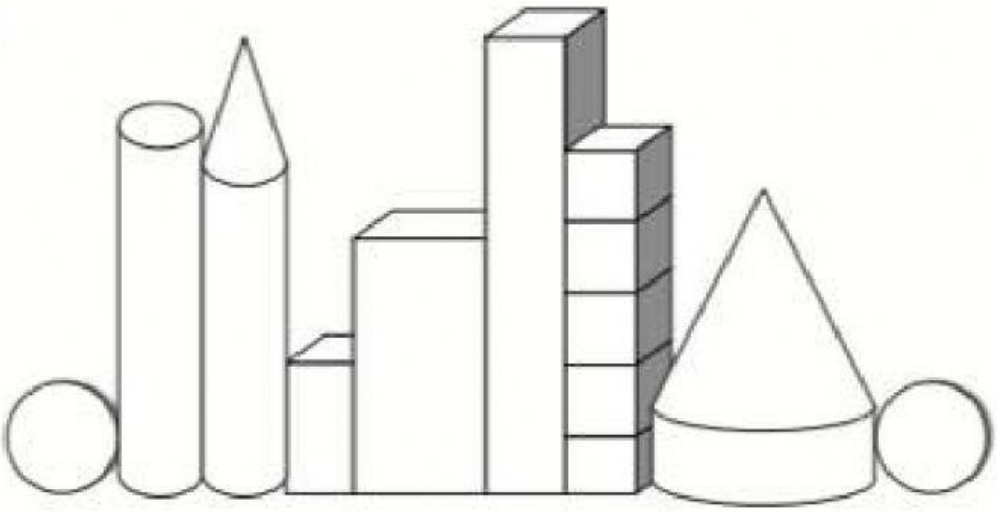

Solid	Number
cuboid	3
cube	5
cone	2
cylinder	3
sphere	2

LIVEWORKSHEETS