Name: _____

Date: _____

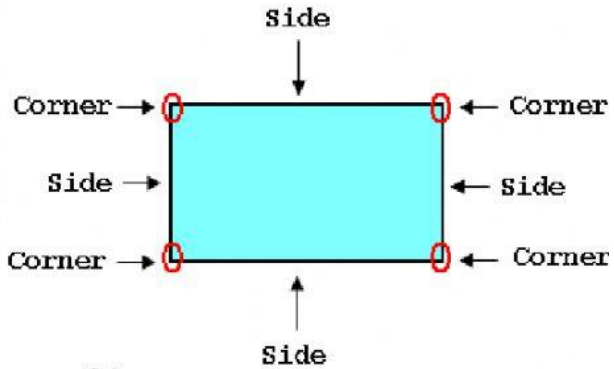

Mathematics: Plane Shapes

Directions: Fill in the blanks by writing the name, sides and corners of each shape.

Shape	Name	Number of Sides	Number of Corners
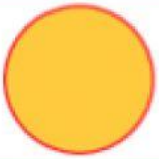	Circle	0	0
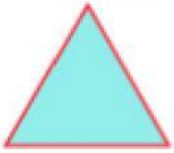			
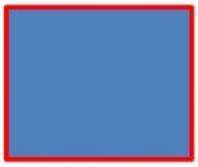	Square		
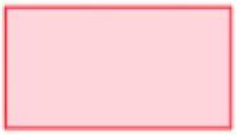			
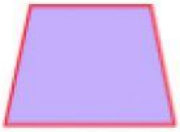			
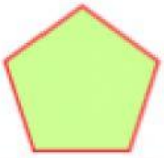			

LIVEWORKSHEETS