SYMMETRIC AND ASYMMETRIC FIGURES

Identify which of the following figures are symmetric. Then, write '**Symmetric**' or '**Not symmetric**' in the box provided.

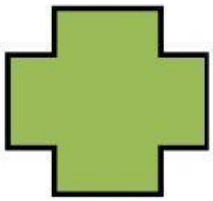	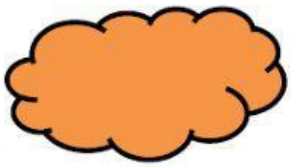	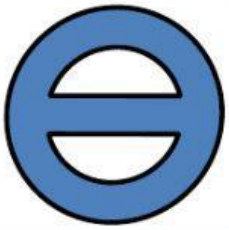
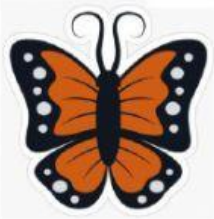	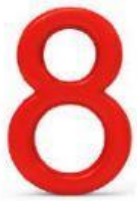	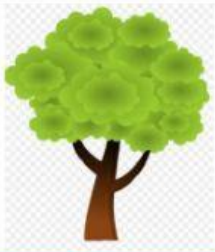
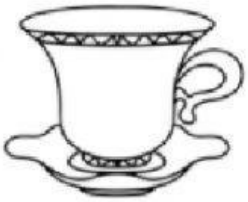	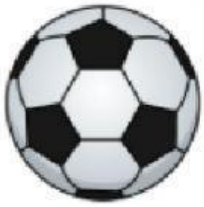	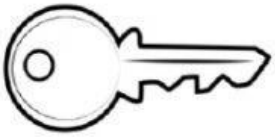
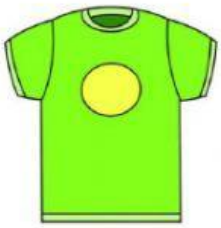	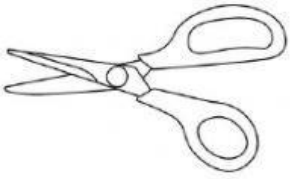	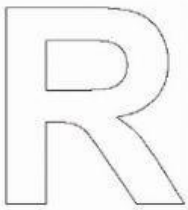

LIVEWORKSHEETS

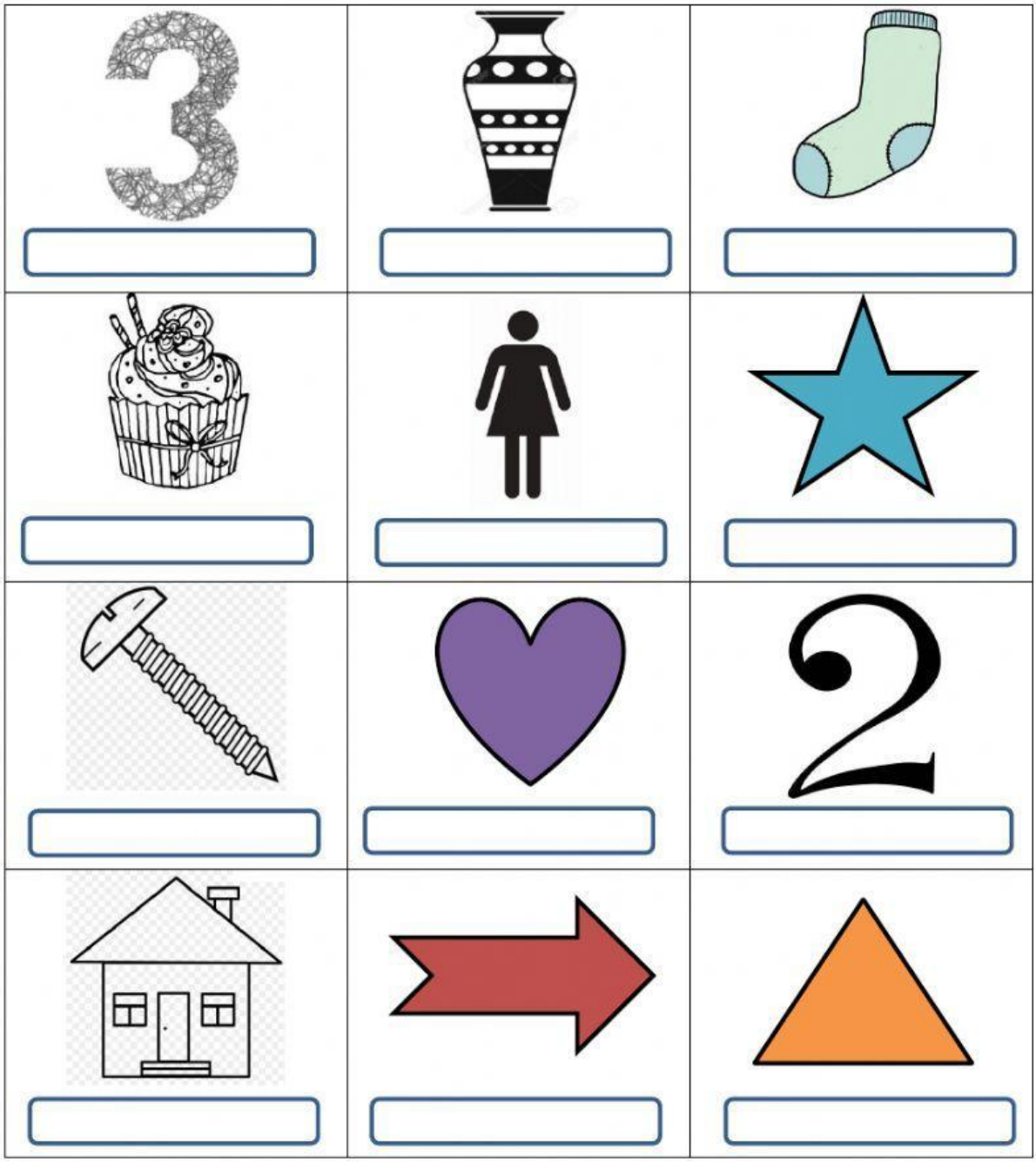

LIVEWORKSHEETS