TRIAM NANACHART POOKAJORN SCHOOL

1st Semester 2021

FINAL EXAM IN MATHEMATICS K1G

Name: _____ **Score:**_____

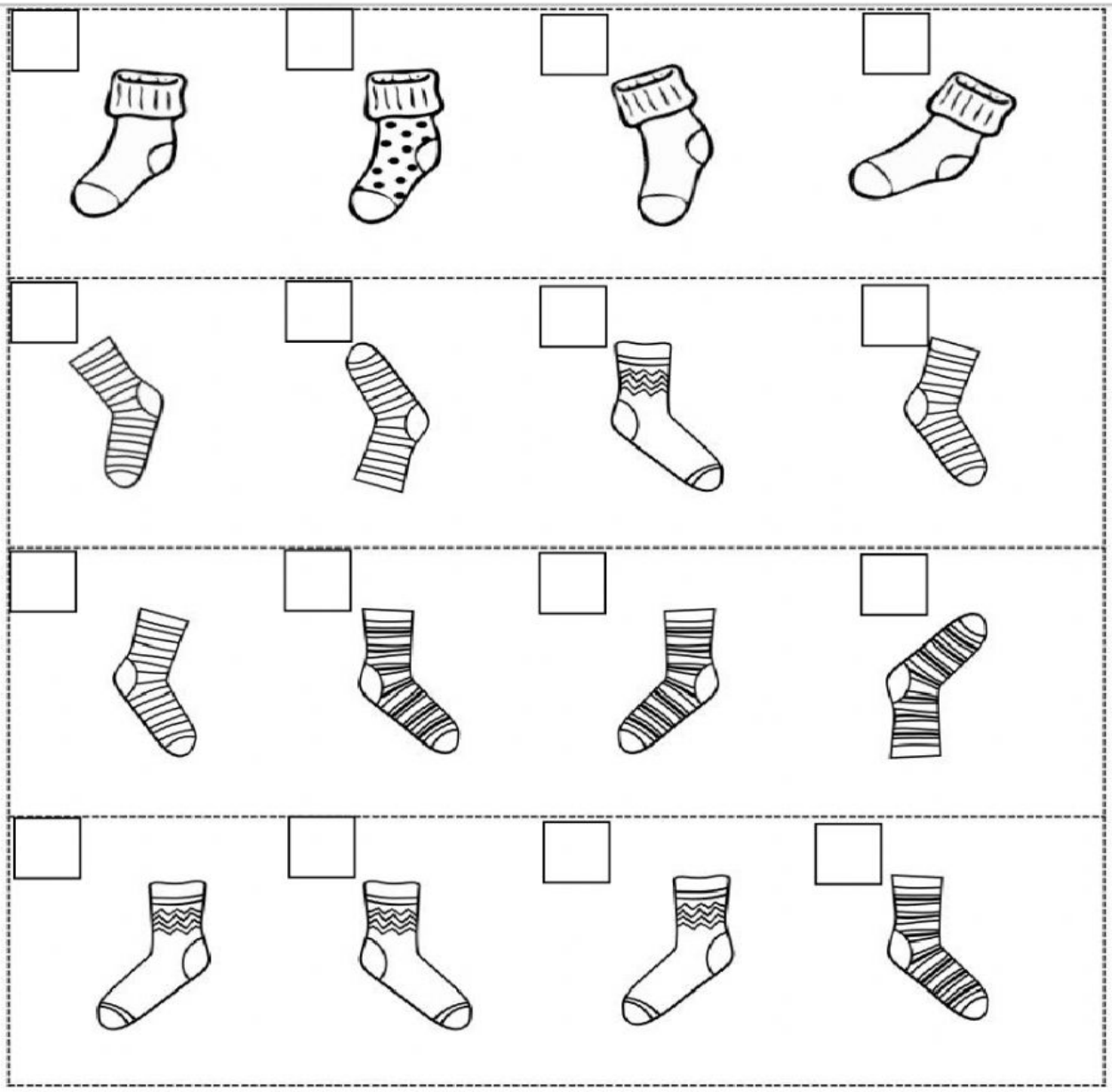

A. Click the box on top of the sock that is of different pattern in each row.(4 point)

LIVEWORKSHEETS

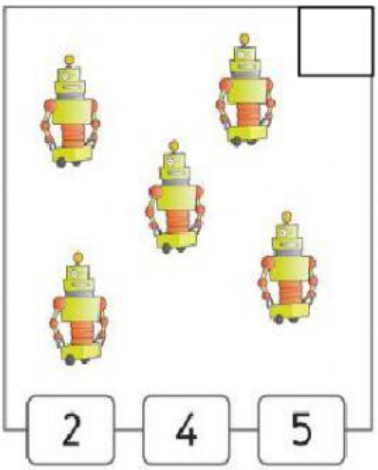

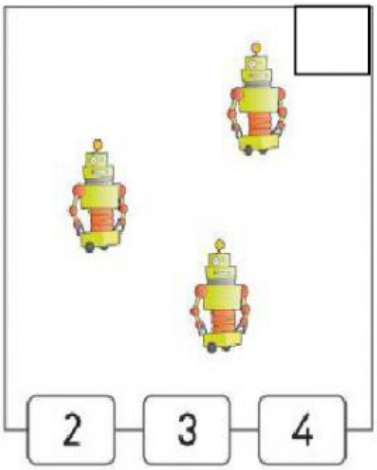

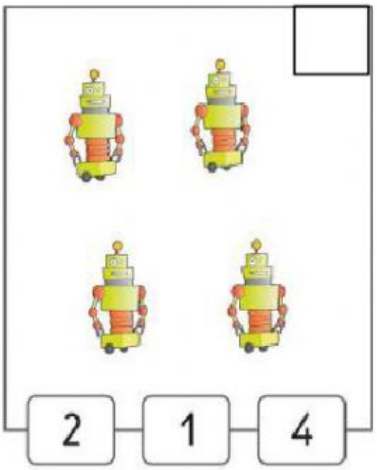

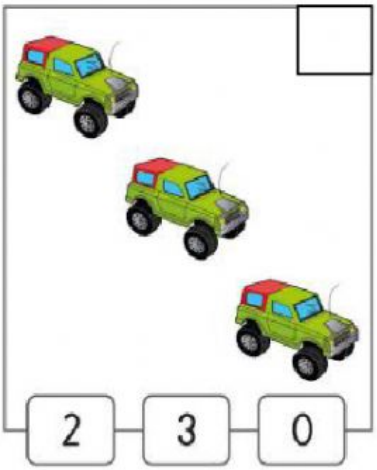

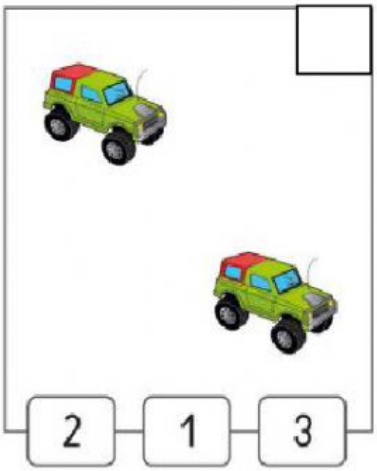

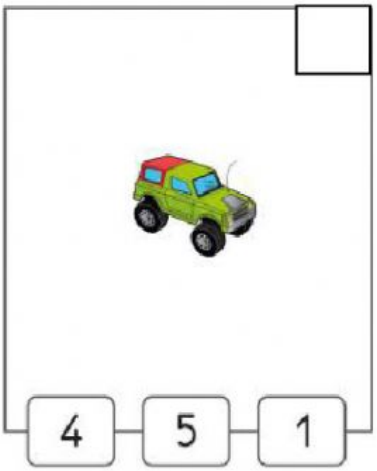

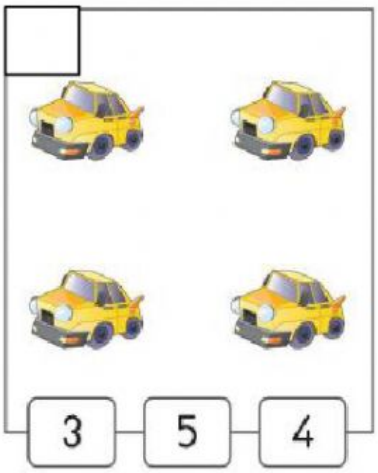

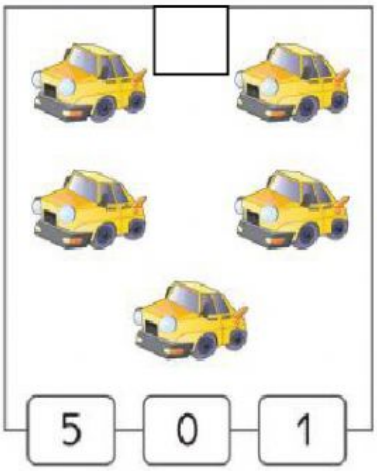

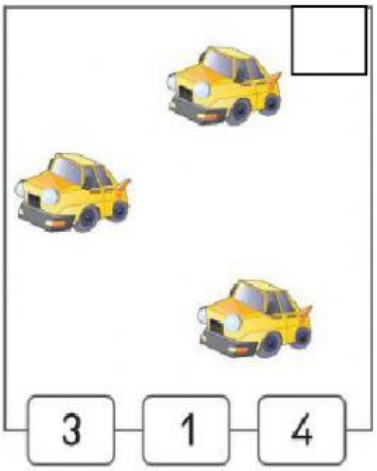

B. In each set, count and drag the correct number on the box provided.(9 points)

LIVEWORKSHEETS

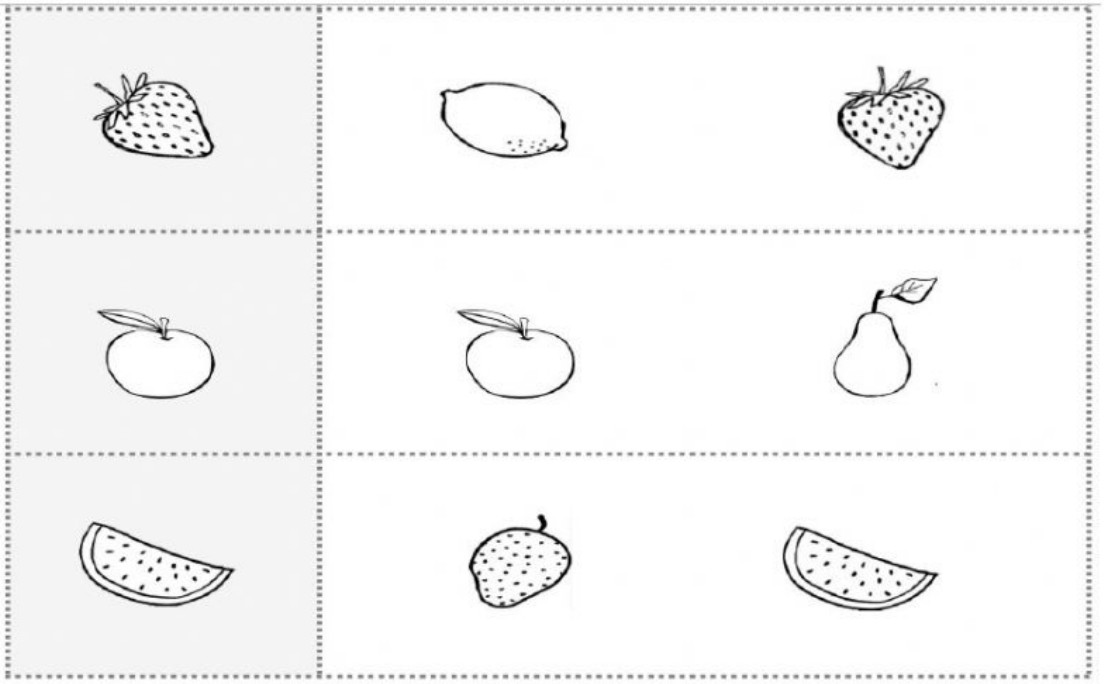

C. Click the fruits that are the same as the ones in the shaded box. (3 points)

D. Match the number word with the numeral.(5 points)

One	3
Five	4
Three	1
Two	5
Four	2

LIVEWORKSHEETS