RECOGNISE THE CLOCK AND TIME

Activity 1

1.

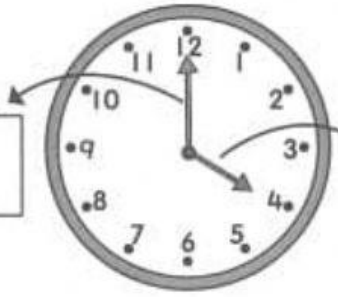

Label "hour hand" and "minute hand".

2. Match.

a

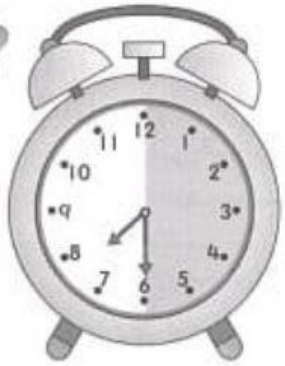

quarter of an hour

b

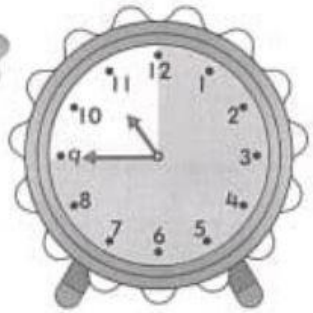

three quarters of an hour

c

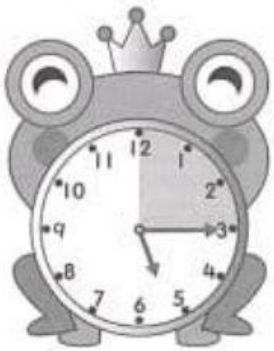

half an hour

LIVEWORKSHEETS