1. Compare the volumes of water and tick the one with the highest volume.

1.

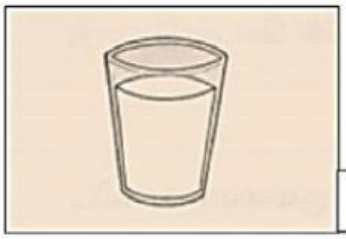

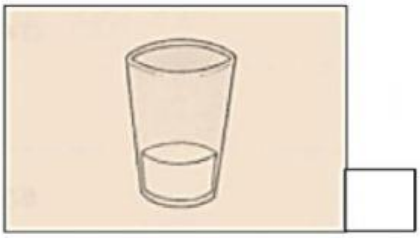

2.

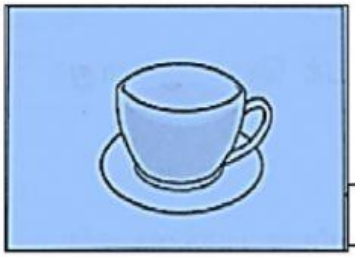

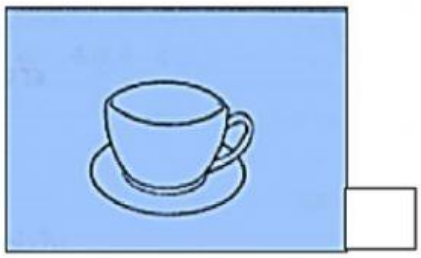

3.

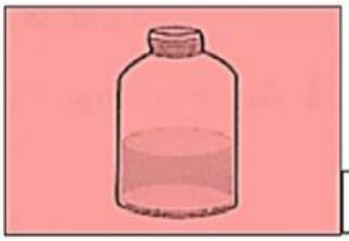

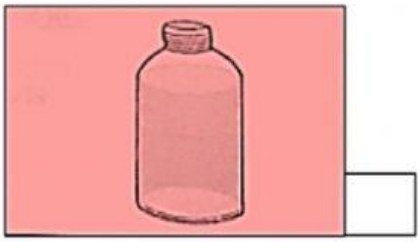

4.

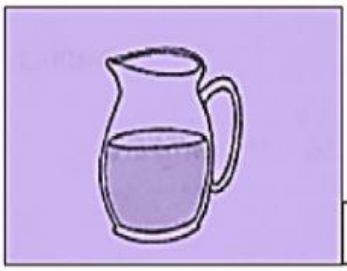

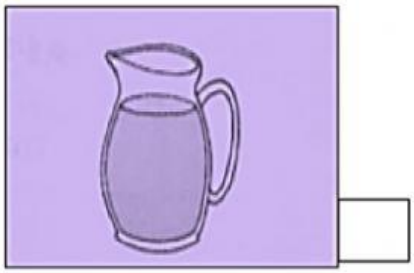

LIVEWORKSHEETS

2. Fill in the boxes with the correct answers

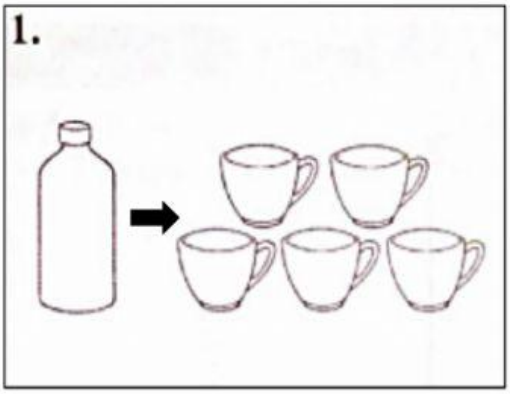

The volume of 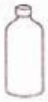 is **equal** to ☐ 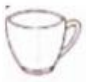

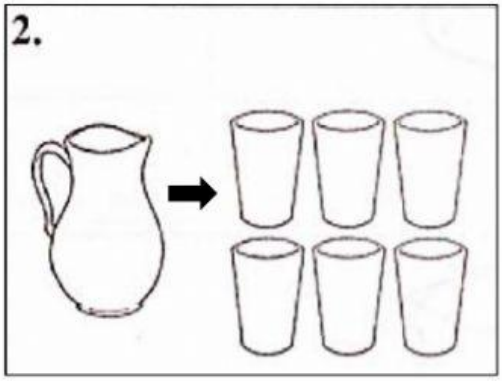

The volume of 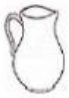 is **equal** to ☐ 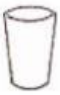

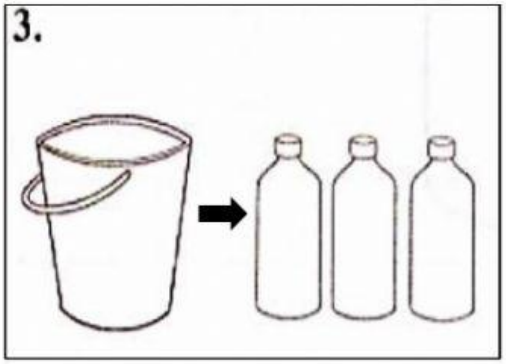

The volume of 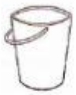 is **equal** to ☐ 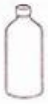

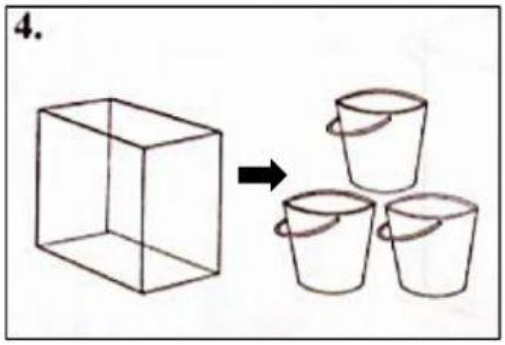

The volume of 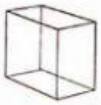 is **equal** to ☐ 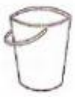

LIVEWORKSHEETS