3-Dimensional Shapes

Skill 2 - 20A

Directions: Write the number of faces, edges, and vertices for each 3-dimensional shape.

3 - dimensional figure	faces	edges	vertices
1. 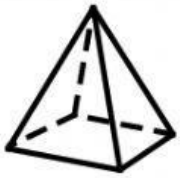 square pyramid	_____	_____	_____
2. 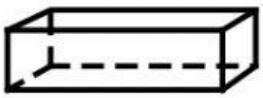 rectangular prism	_____	_____	_____
3. 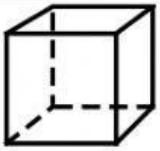 cube	_____	_____	_____
4. 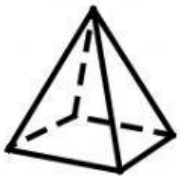 square pyramid	_____	_____	_____
5. 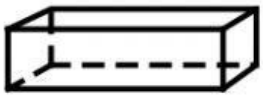 rectangular prism	_____	_____	_____

LIVEWORKSHEETS