Secretaria de Estado da Educação

Somos todos GOIÁS

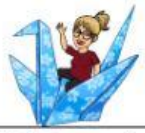

Nome:		Data: ____/ __/
Unidade Escolar:	**Colégio Est. Inácio Pinheiro Paes Leme**	
Componente Curricular:	**Atividades Adaptadas**	
ALUNO (A):		

1 LIGUE OS OBJETOS AS SUAS FORMAS GEOMÉTRICAS?

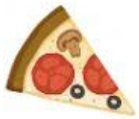

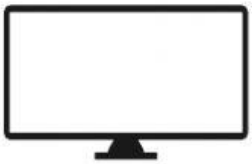

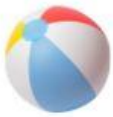

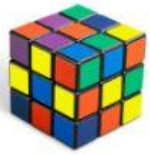

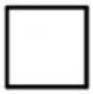

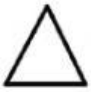

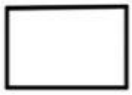

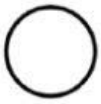

2 CLIQUE NOS TRIÂNGULOS ABAIXO:

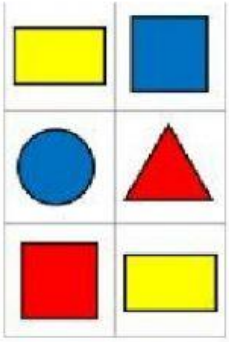

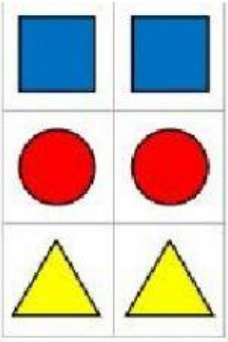

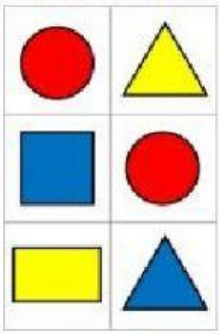

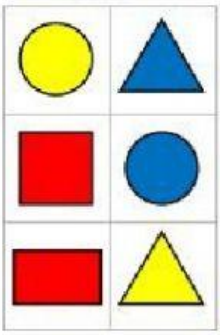

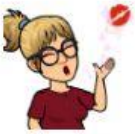

LIVEWORKSHEETS

3 CLIQUE NOS QUADRADOS ABAIXO:

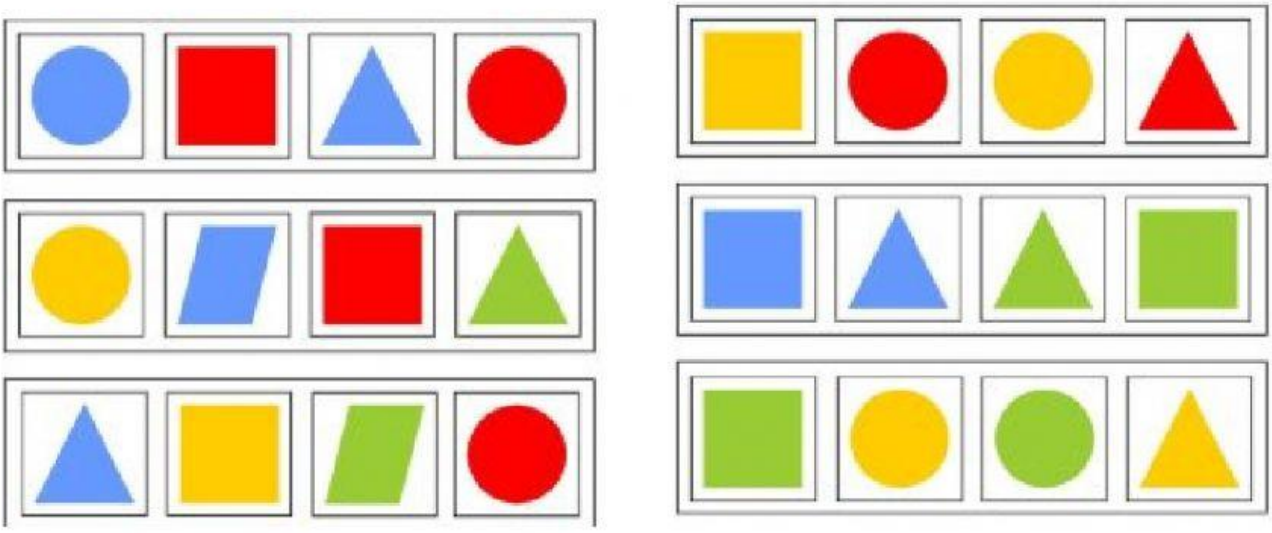

4 CLIQUE NOS CÍRCULOS ABAIXO:

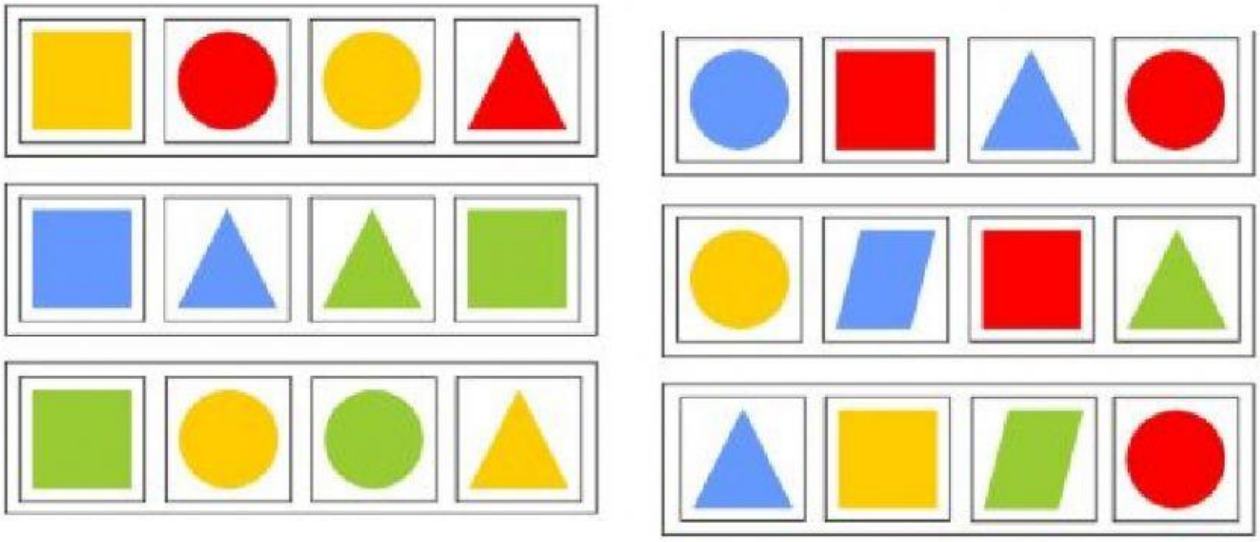

5 CLIQUE NAS FIGURAS QUE PARECEM COM O QUADRADO:

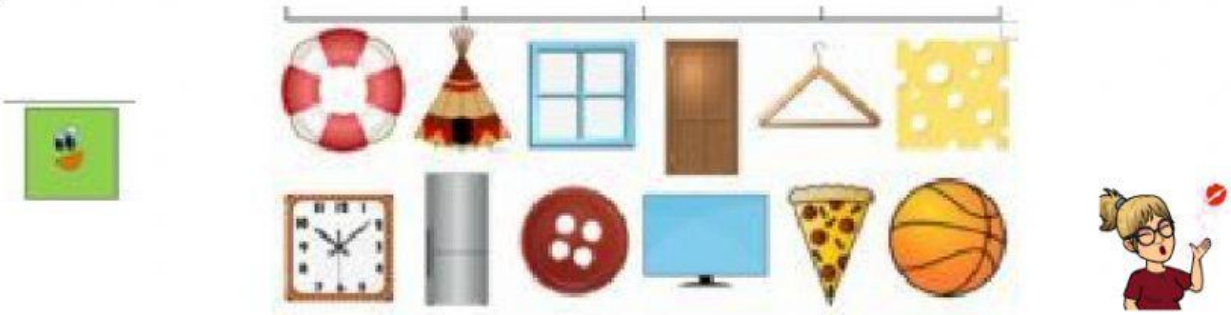

LIVEWORKSHEETS

6

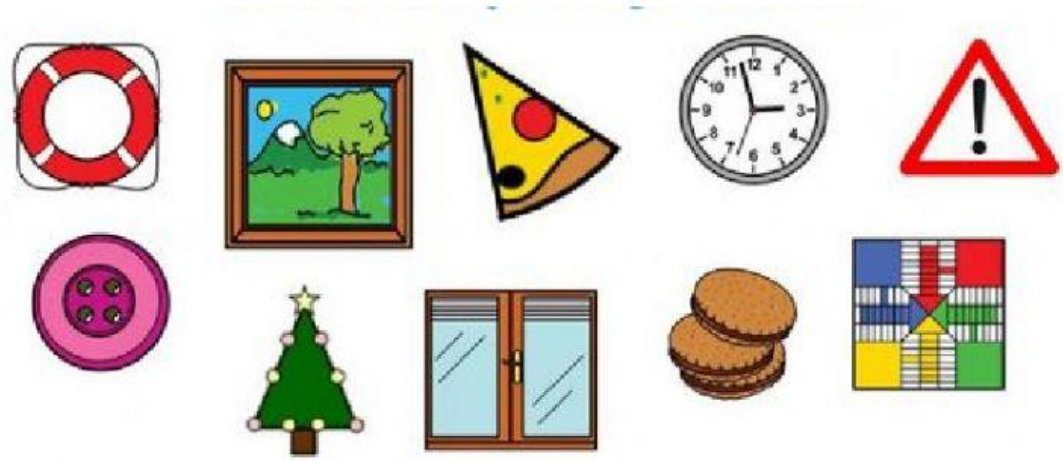

CLIQUE NAS FIGURAS QUE PARECEM COM O TRIÂNGULO:

7

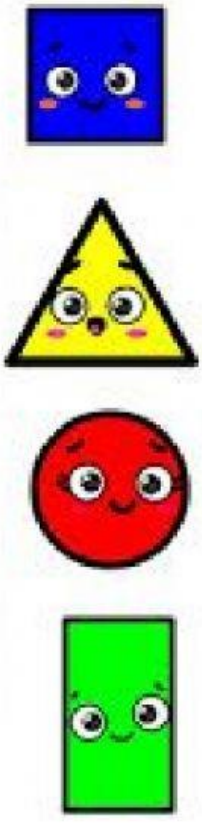

LIGUE AS FIGURAS AO NOME CORRETOS;

RETÂNGULO

CÍRCULO

QUADRADO

TRIÂNGULO

LIVEWORKSHEETS