## Activity 3

1.

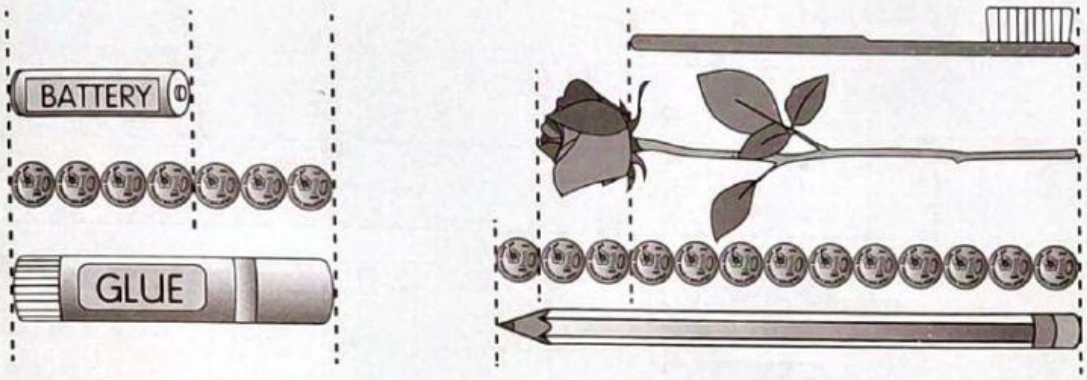

Write the length of the objects.

a. The length of GLUE is equal to [ ] .

b. The length of BATTERY is equal to [ ] .

c. The length of is equal to [ ] .

d. The length of is equal to [ ] .

e. The length of is equal to [ ] .

2. Compare the length of the objects above.

a. The battery is [shorter] than the glue.

b. The rose is [ ] than the toothbrush.

c. The pencil is the [ ] than all the objects.



LIVEWORKSHEETS

## Activity 4

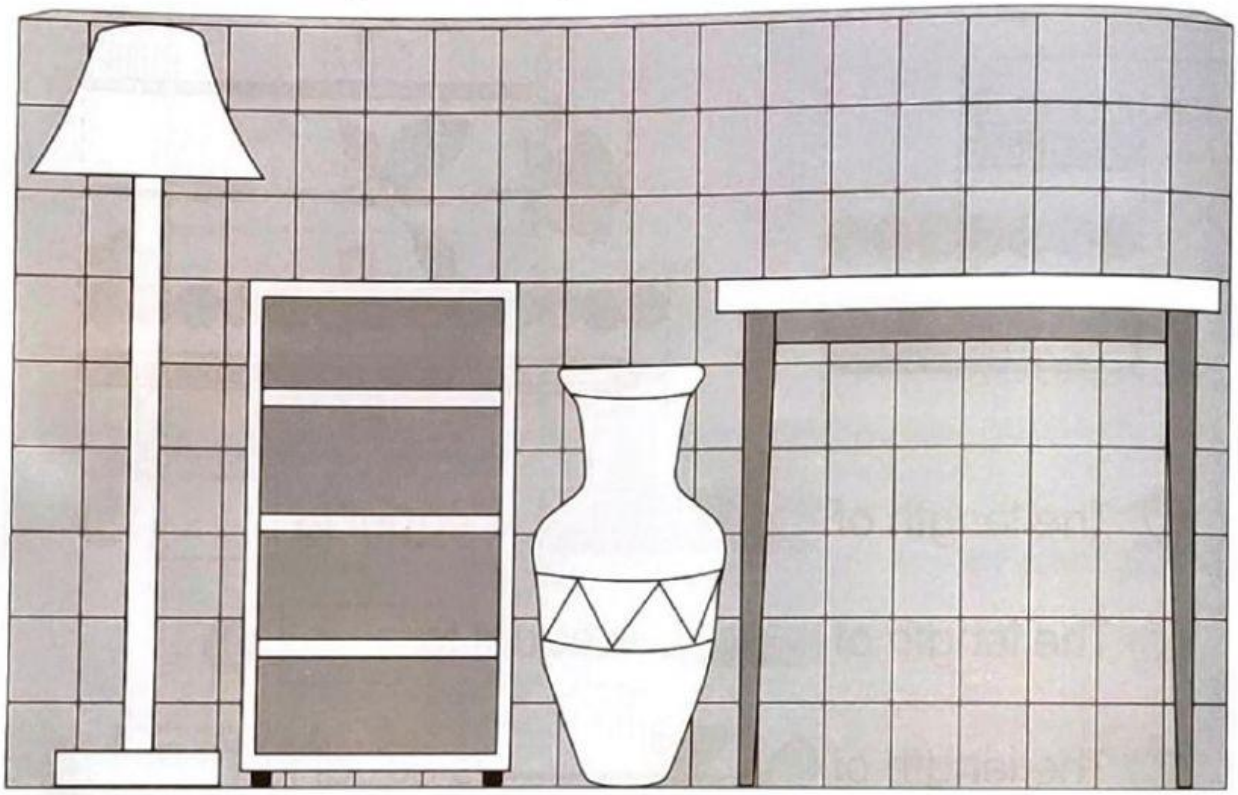

Measure the objects using the tiles. Fill in the blanks.

a The height of the lamp is equal to _____ .

b The height of the book rack is equal to _____ .

c The height of the table is equal to _____ .

d The height of the vase is equal to _____ .

e _____ is the same height as _____ .

f _____ is the shortest.

g _____ is the tallest.



LIVEWORKSHEETS