AREA OF COMPOUND SHAPES WORKSHEET

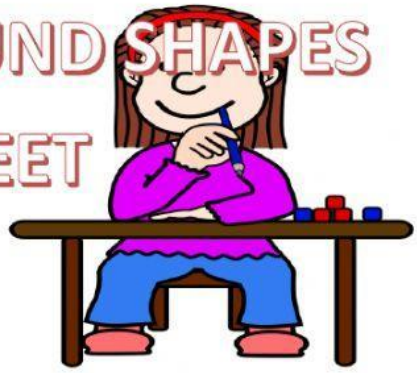

NAME:

GRADE:

Find the area of the following compound shapes. Keep your answers to 2 decimal places. $\pi = 3.14$

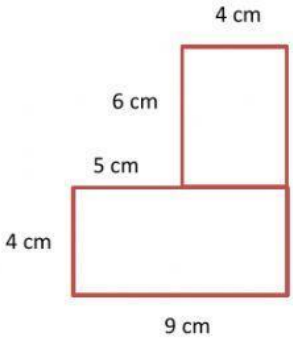

cm^2

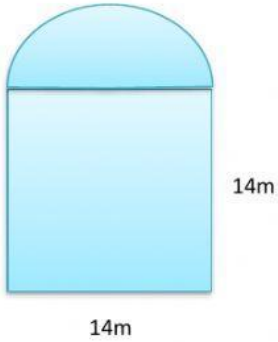

m^2

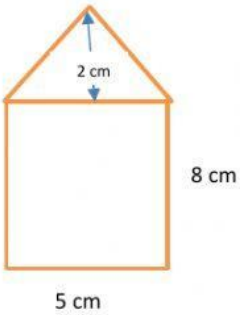

cm^2

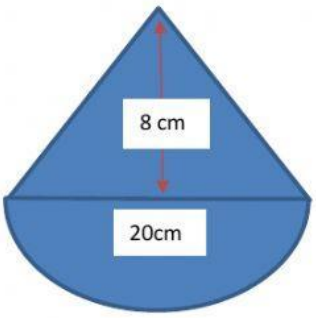

cm^2

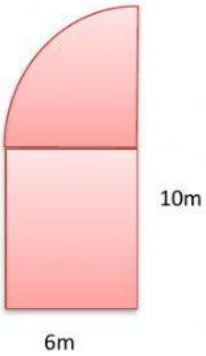

m^2

LIVEWORKSHEETS