NIRMALA KIDS CARE
FIRST TERM EXAMINATION (2021 -22)
SUBJECT – MATHS CLASS – L.K.G

TICK THE TALL OBJECT

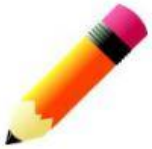	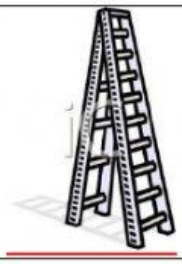
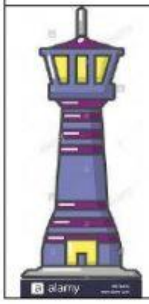	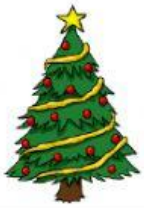

TICK THE SHORT OBJECTS

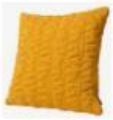	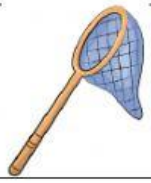
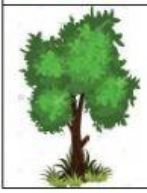	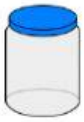

LIVEWORKSHEETS

TICK THE SAME OBJECT

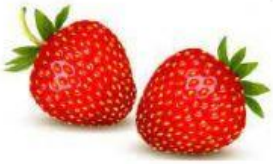	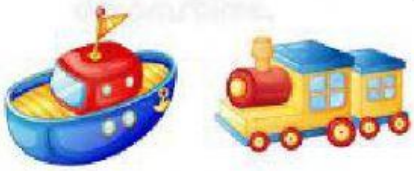
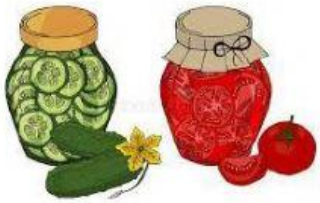	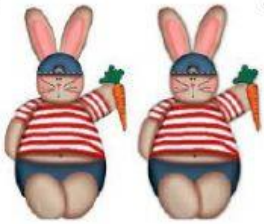

LIVEWORKSHEETS

Q2 COUNT THE OBJECTS AND MATCH WITH CORRECT NUMBER

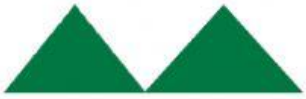

8

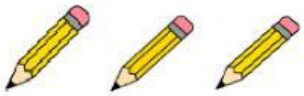

7

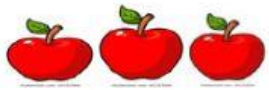

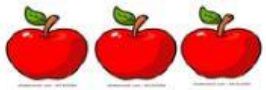

3

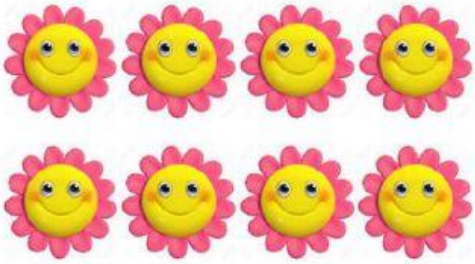

2

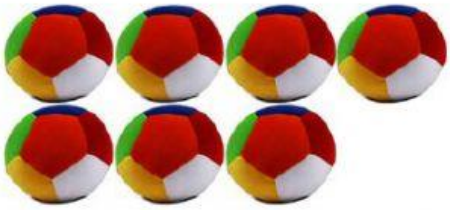

6

LIVEWORKSHEETS

LIVEWORKSHEETS