Anuban Khaochakan School

Intensive English Program (I.E.P.)

Subject: Math 2 Topic: Multiplication

Name: _____

Match the multiplications that give the same product.

1.	56 x 3	27 x 4
2.	78 x 2	21 x 8
3.	15 x 6	65 x 7
4.	12 x 9	39 x 4
5.	91 x 5	9 x 10

LIVEWORKSHEETS