Name:_____

Here are scientific diagrams of pieces of equipment. Name each piece of equipment by filling in the missing letters.

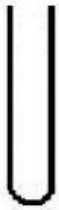	t __ __ __ tu __ __	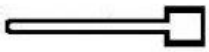	__ __ amp
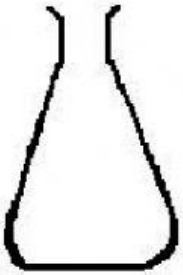	c __ __ __ __ l fl __ __ __	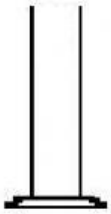	__ easu__ __ __ __ cy __ __ __ d __ r
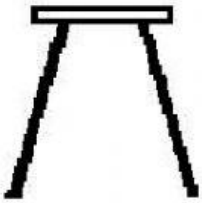	t __ __ __ __ d st __ __ __	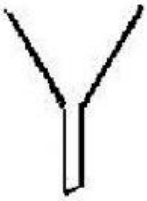	fil __ __ __ __ __ __ nel
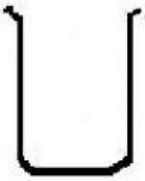	b __ __ k __ __		w __ __ __ __ a __ z __
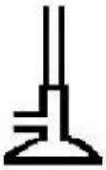	B __ __ s __ __ __ ur __ er	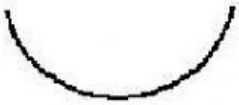	evap __ __ __ ting __ __ __ __ n

LIVEWORKSHEETS