FINDING LENGTHS IN UNITS

1		stands for 1 unit

1)

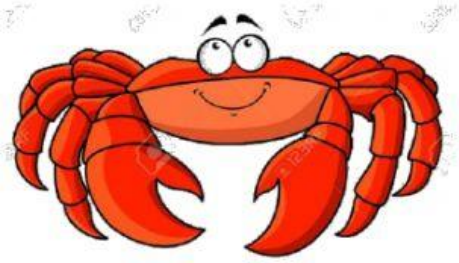

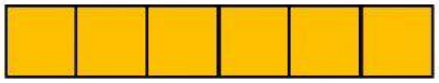

How many units long?

Answer: The crab is about _____ units long.

2)

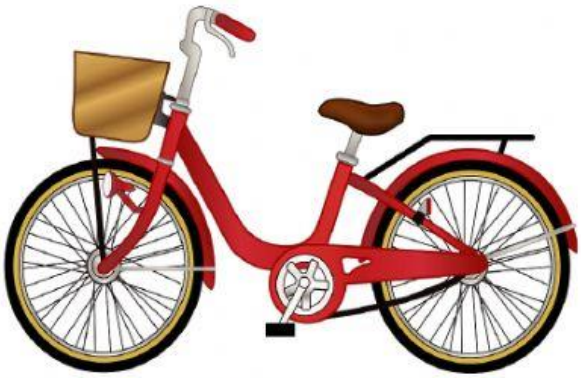

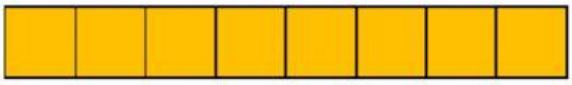

How many units long?

Answer: The bicycle is about_____units long.

LIVEWORKSHEETS

3)

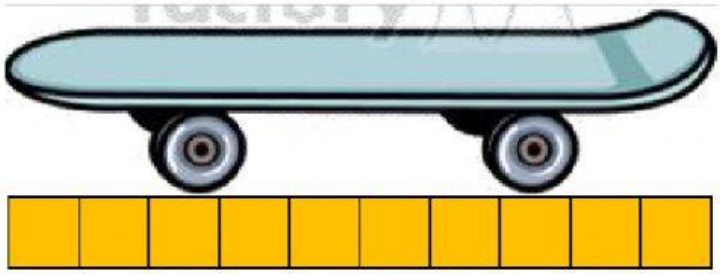

How many units long?

Answer: The skateboard is about_____units long.

4)

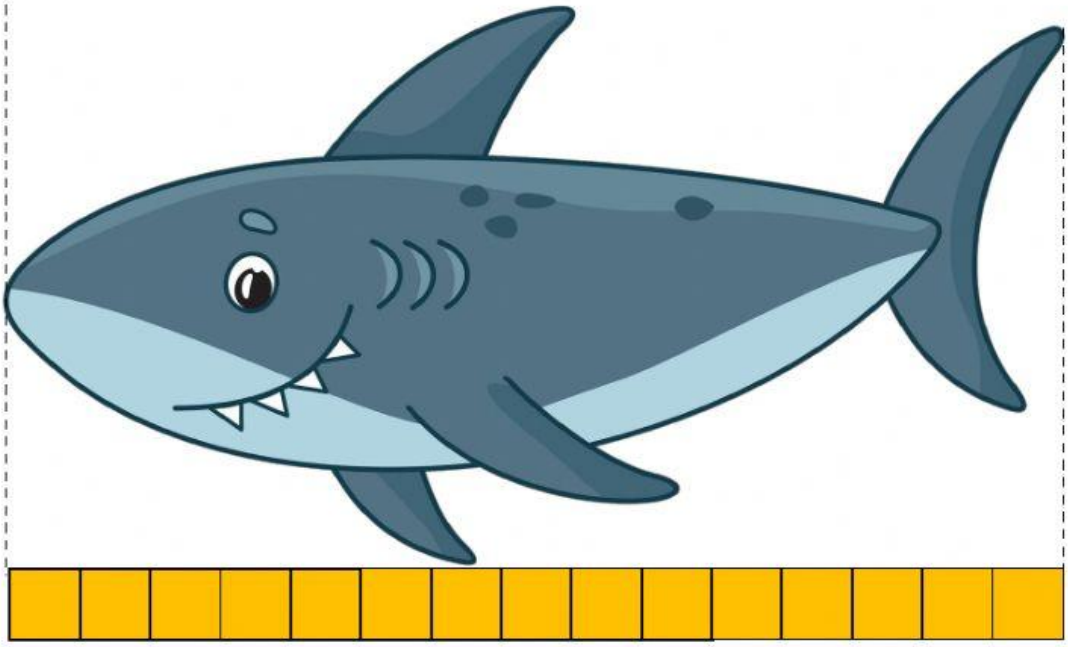

How many units long?

Answer: The shark is about _____units long.

LIVEWORKSHEETS

5)

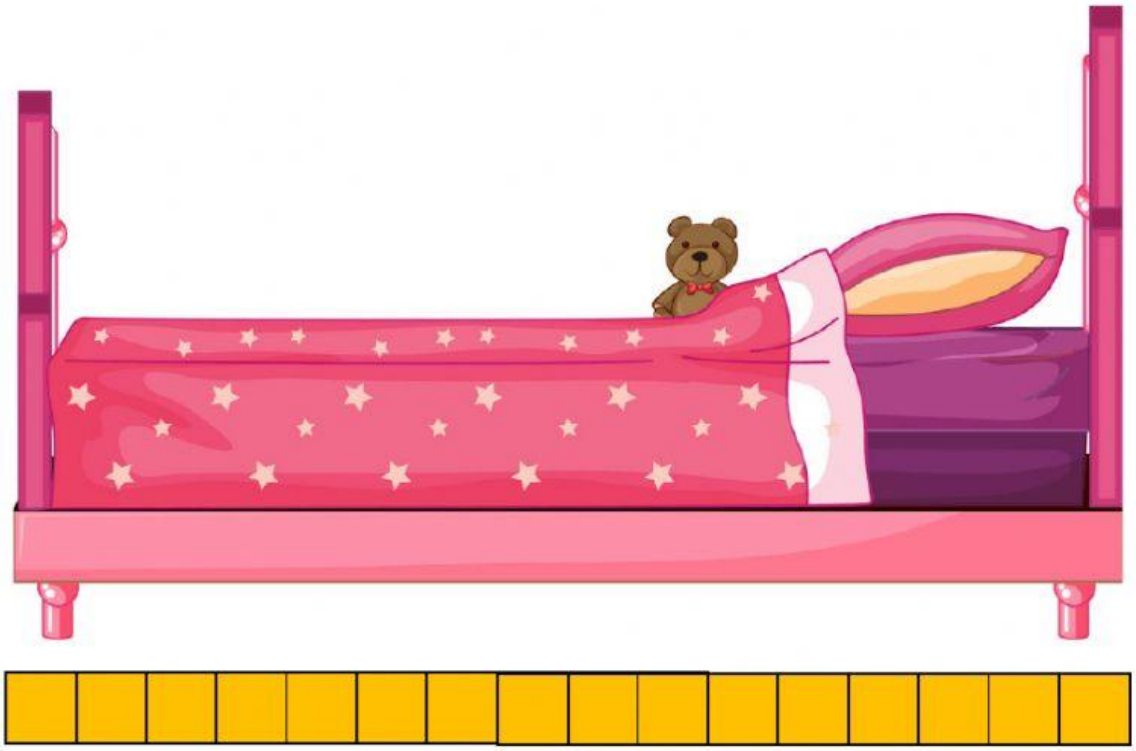

How many units long?

Answer: The bed is about_____units long.

6)

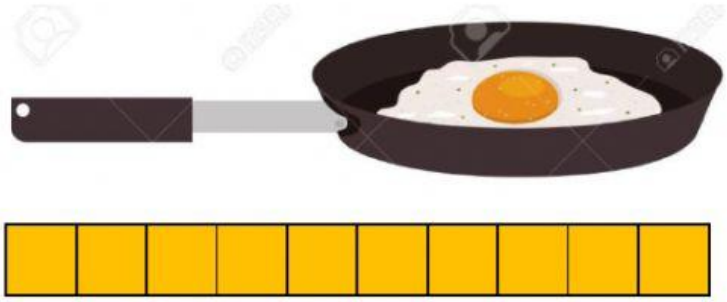

How many units long?

Answer: The frying pan is about _____units long.

LIVEWORKSHEETS