Term 1 - 2021-2022
Year Reception - Math
Live Worksheet

1. Write the sides and vertices of the given shapes.

Shapes	Sides	Vertices
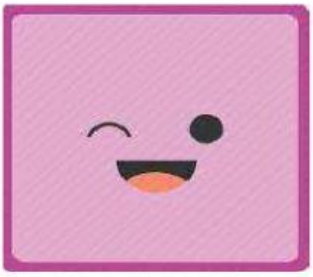		
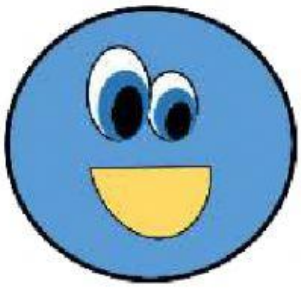		
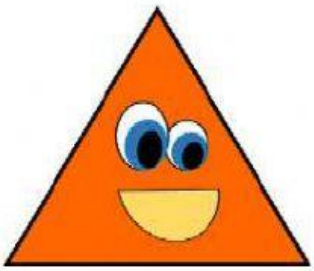		
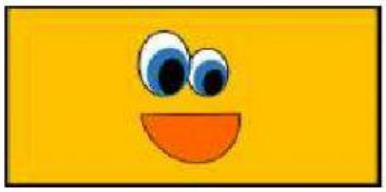		

LIVEWORKSHEETS

2.

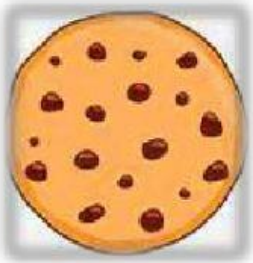

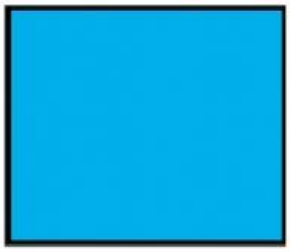

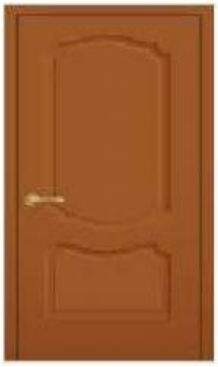

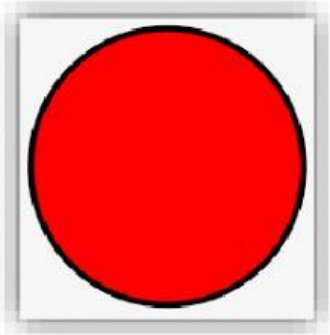

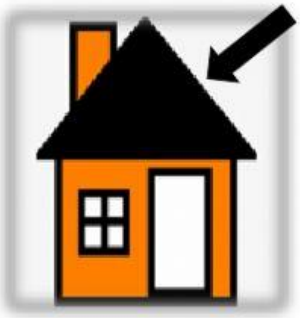

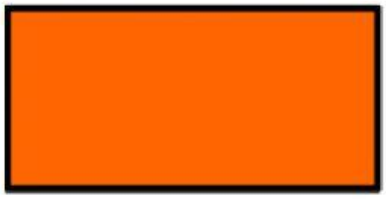

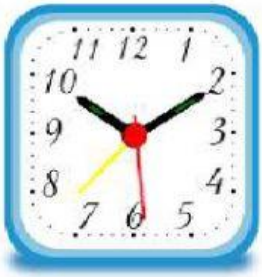

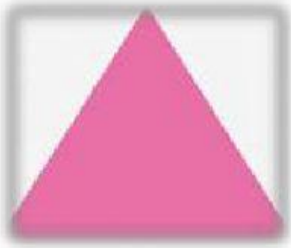

Match the objects to the correct shapes.

LIVEWORKSHEETS

LIVEWORKSHEETS