Name: _____

Mathematics

Counting

Count the number of objects in each group and write the number in the box below.

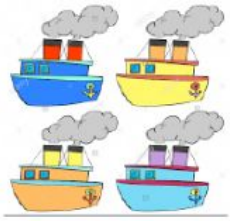	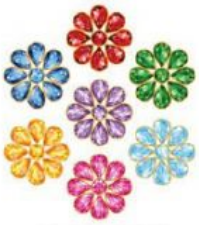	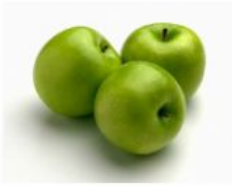	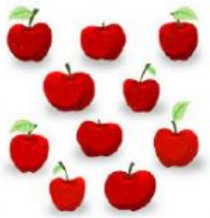	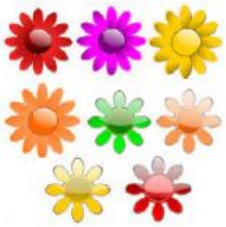
4				
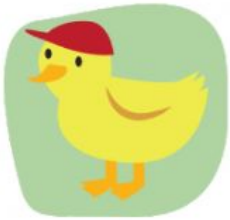	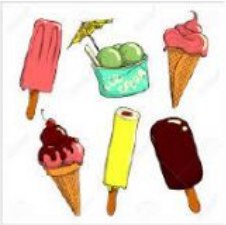	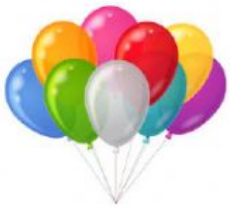	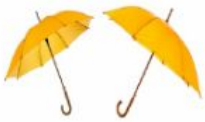	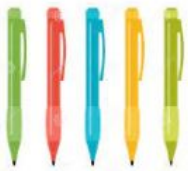

Created by Ms. J. Jones

LIVEWORKSHEETS