FRACTION MODELS TO PERCENTAGE

Learning objective:

- I am able to read fractions models and write in percentages.

Step to success:

- Count the number of shaded or unshaded
- Change to percentage.

Write the percentages of the shaded parts of the blocks below.

1 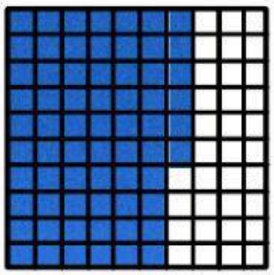 = ____ %

2 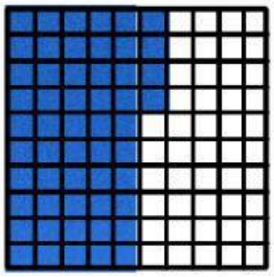 = ____ %

3 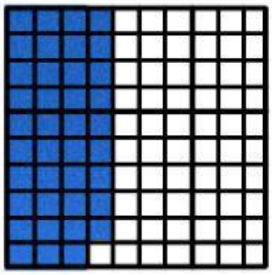 = ____ %

4 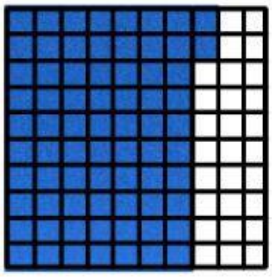 = ____ %

5 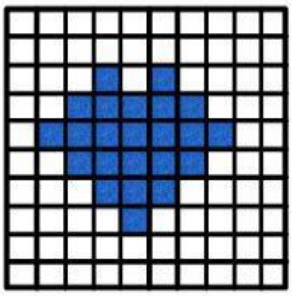 = ____ %

6 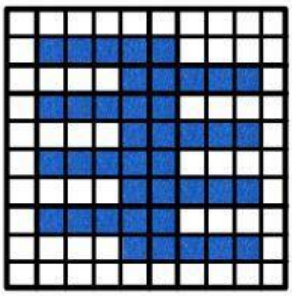 = ____ %

7 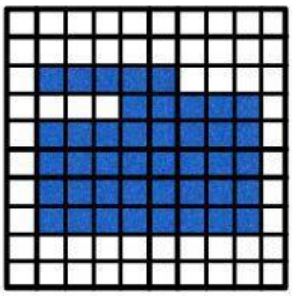 = ____ %

8 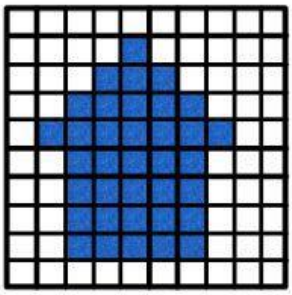 = ____ %

LIVEWORKSHEETS