Seri Mulia Sarjana
International School
Moulding Global Citizens

Numeracy Activity: Reception

Worksheet Title: Tell time by hour past the hour

Activity No: HBL Week 4

Draw a line to match the correct time.

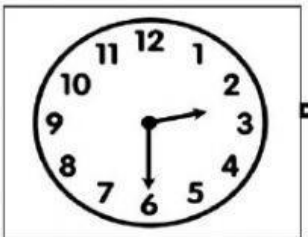

8:30

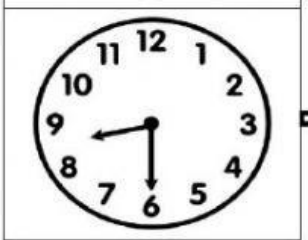

4:30

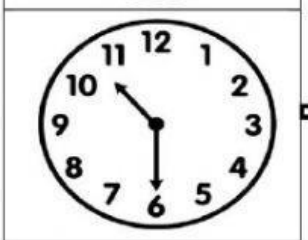

2:30

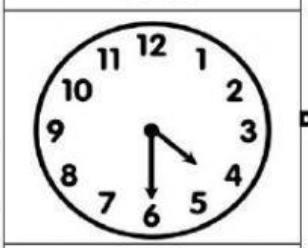

7:30

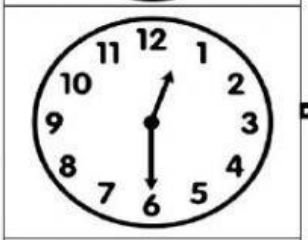

10:30

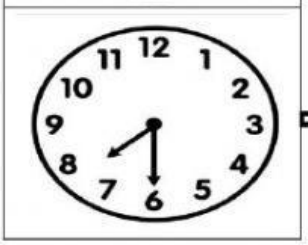

12:30

LIVEWORKSHEETS