Comparing Numbers (More than or Less than)

Kindergarten Numbers Worksheet

Example: 5 is greater than 3, so we write 5 > 3

Place > or < between the numbers.

1) 6 _ 15

2) 2 _ 9

3) 11 _ 12

4) 8 _ 18

5) 2 _ 6

6) 18 _ 13

7) 2 _ 5

8) 13 _ 15

9) 11 _ 3

10) 9 _ 9

11) 18 _ 1

12) 5 _ 19

LIVEWORKSHEETS

Longer / Shorter

Grade 1 Measurement Worksheet

Look at the pictures in the boxes. Answer the question by circling the correct picture.

Which is longer? 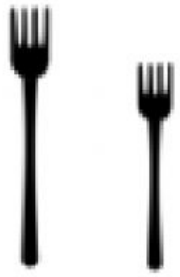	**Which is shorter?** 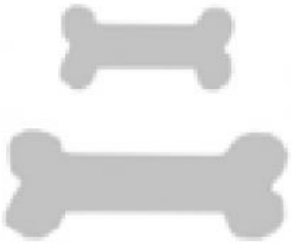
Which is shorter? 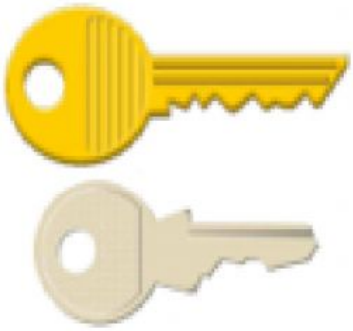	**Which is longer?** 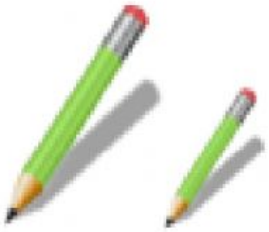
Which is longer? 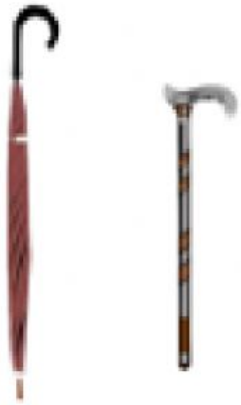	**Which is shorter?** 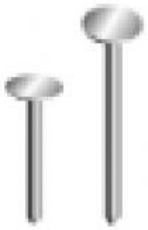

LIVEWORKSHEETS

Longer / Shorter

Grade 1 Measurement Worksheet

Look at the pictures in the boxes. Answer the question by circling the correct picture.

Which is longer? 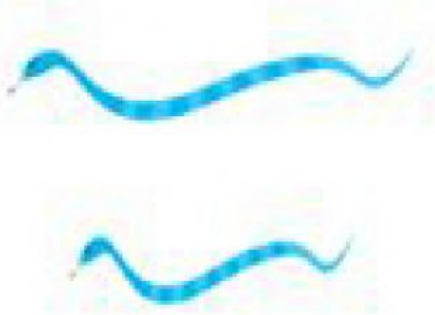	**Which is shorter?** 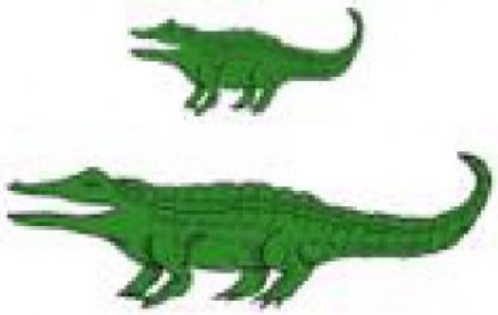
Which has shorter ears? 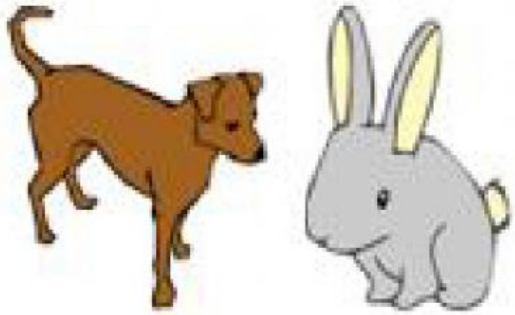	**Which has longer legs?** 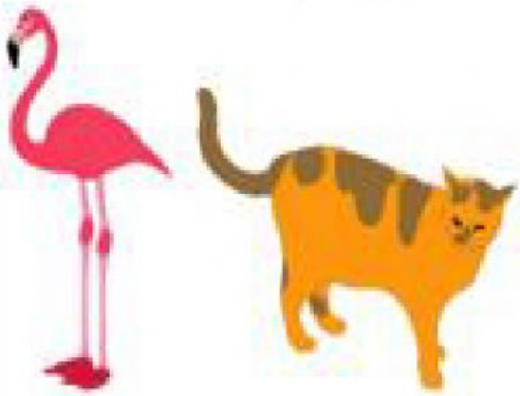
Which has a longer tail? 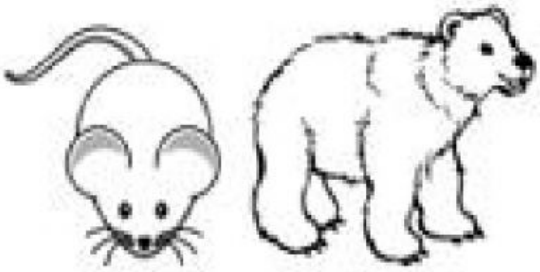	**Which has a longer neck?** 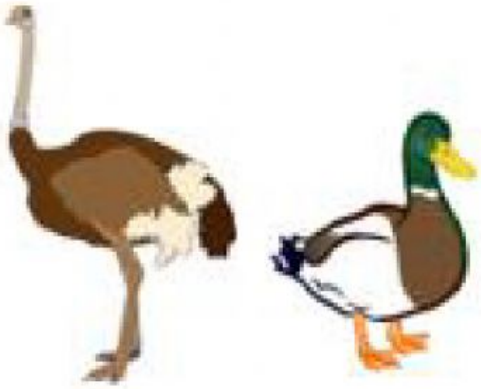

LIVEWORKSHEETS

Order the heights of 3 objects

Grade 1 Measurement Worksheet

Order the three objects from the shortest to the tallest. Write "1" under the shortest object and "3" under the tallest object.

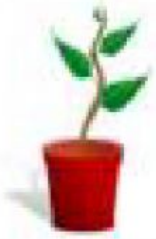	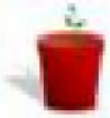	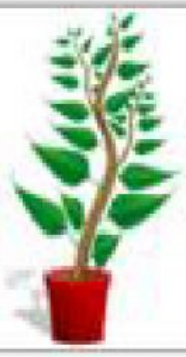
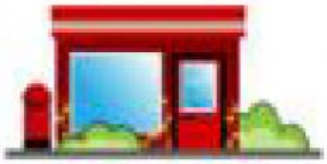	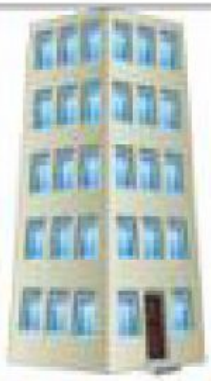	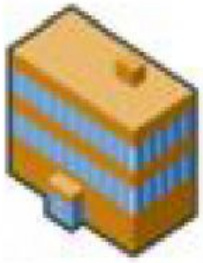
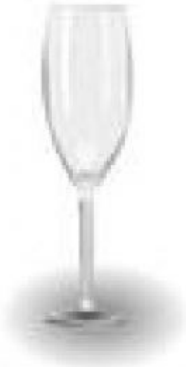	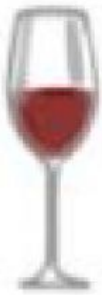	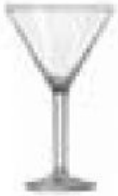

LIVEWORKSHEETS

Taller / shorter

Grade 1 Measurement Worksheet

Look at the pictures in the boxes. Answer the question by circling the correct picture.

Which is taller? 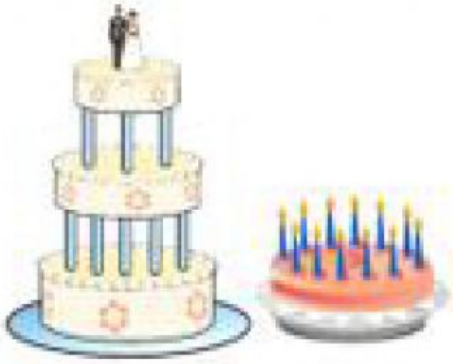	**Which is shorter?** 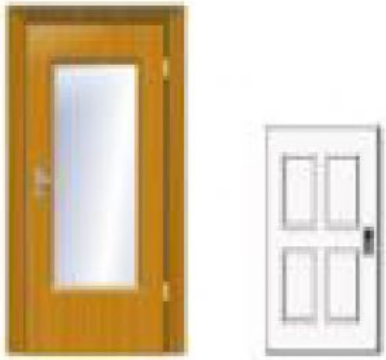
Which is shorter? 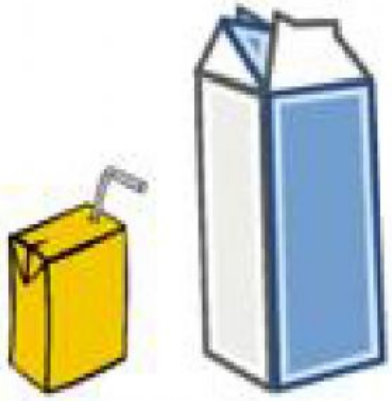	**Which is taller?** 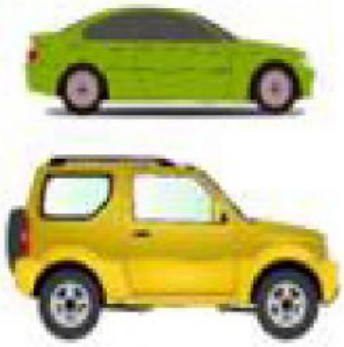
Which is taller? 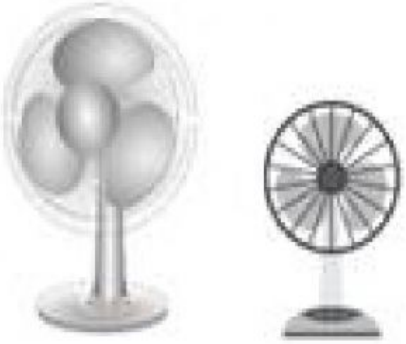	**Which is shorter?** 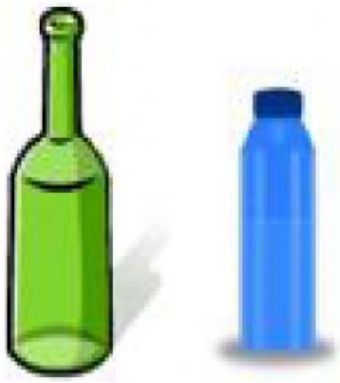

LIVEWORKSHEETS