What time is it?

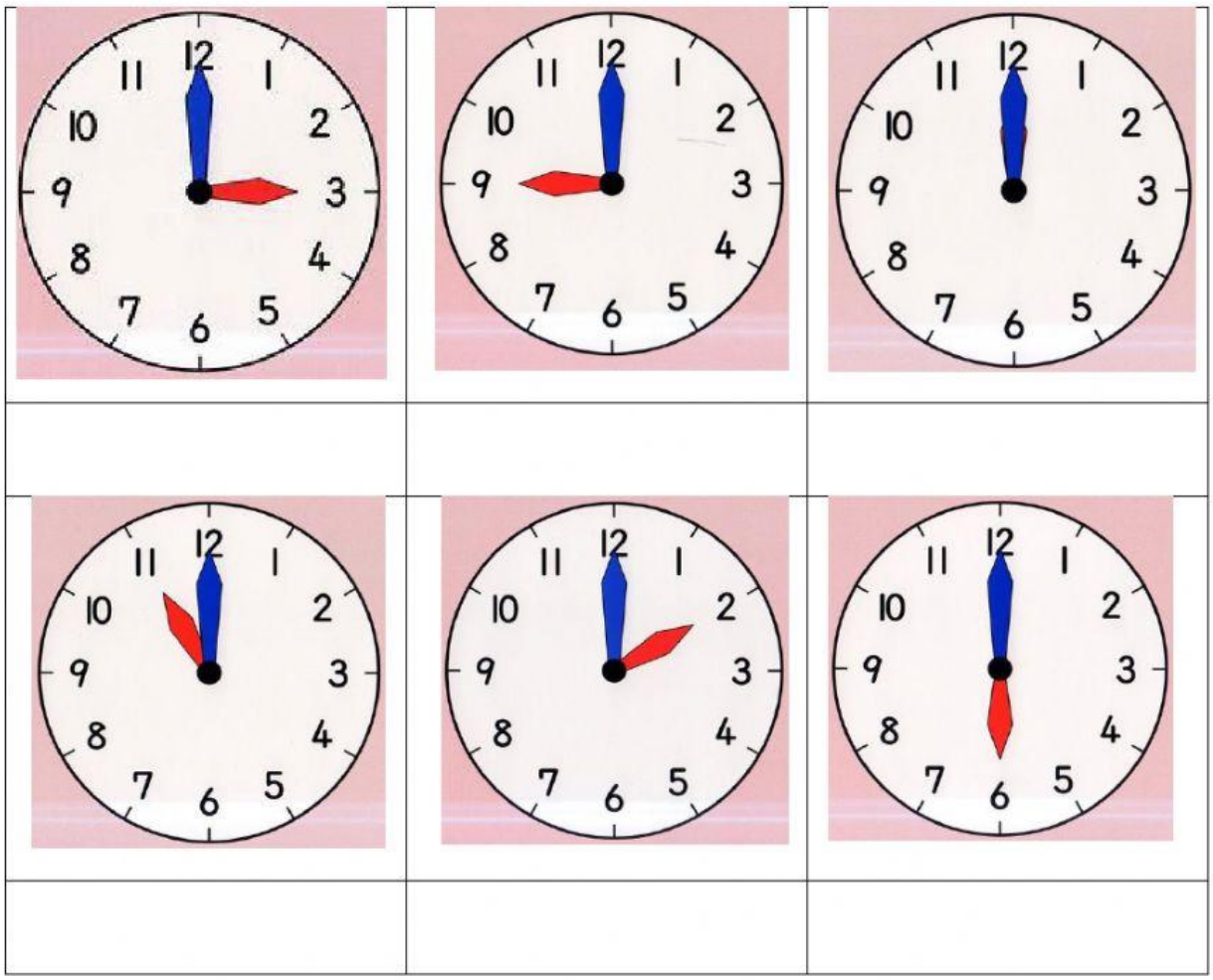

Write the correct time under each clock:

Match the digital time to the time written in words:

3:00 | 10:00 | 6:00 | 4:00

4 o'clock | 10 o'clock | 3 o'clock | 6 o'clock

LIVEWORKSHEETS