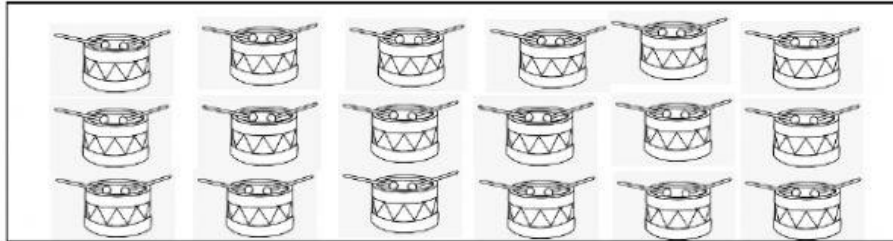


Estimation

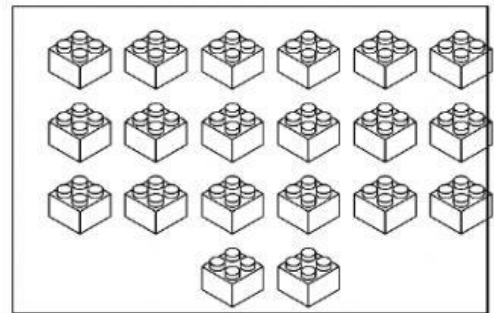
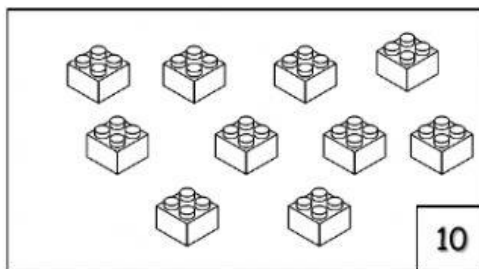
1. *Make a guess than count.*



There are about ____ drums.

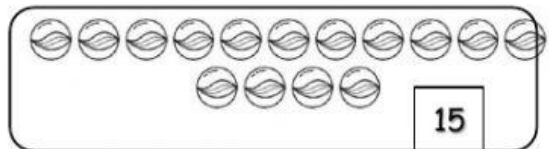
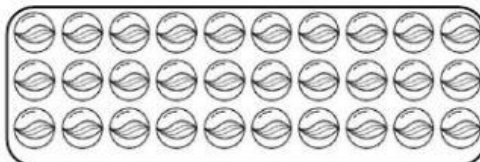
There are ____ drums.

2. Estimate the quantity of the objects. Write "more than" or "less than".




The blocks is _____ 10.

3. Estimate the quantity.



The number of marble is about 30.

4. Approximate the objects



There are about _____ buttons .

There are ____ drums