Addition

Count the objects in each box. Add the number of objects in both boxes and write the total in the last box.

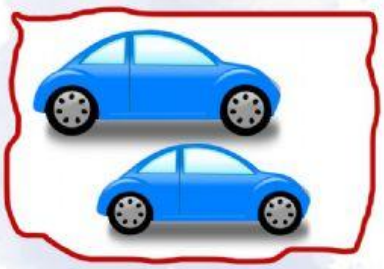

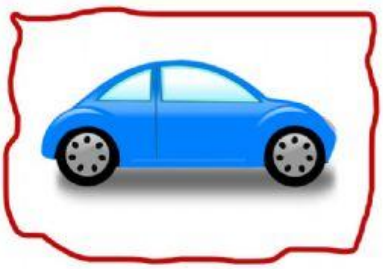

___ + ___ = ___

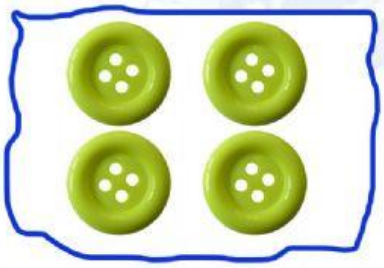

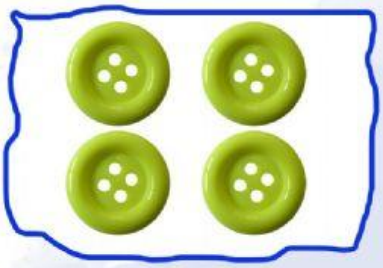

___ + ___ = ___

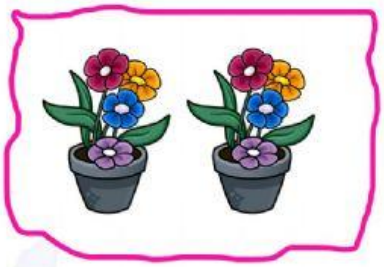

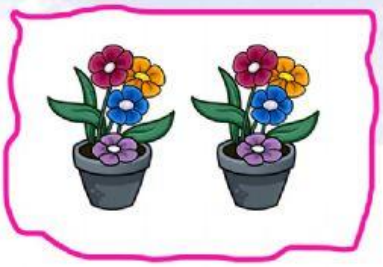

___ + ___ = ___

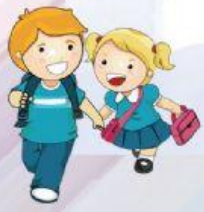

MATHSDIARY.com
LIVEWORKSHEETS