Mathematics (3 & 4 Years)

Topic: Long and short

Choose the correct object based on the statement given.

1.

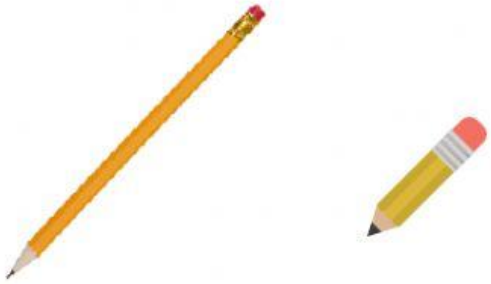

long

2.

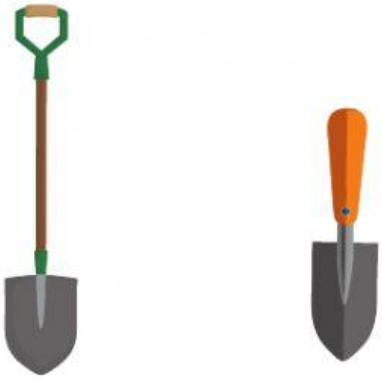

short

3.

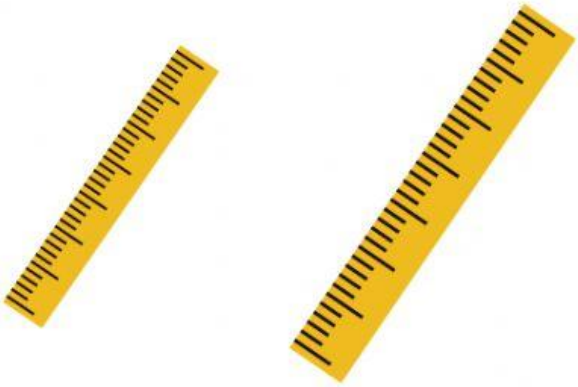

long

4.

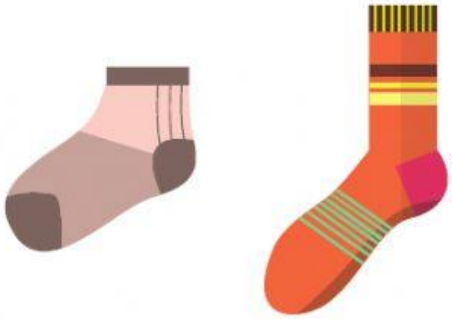

short

5.

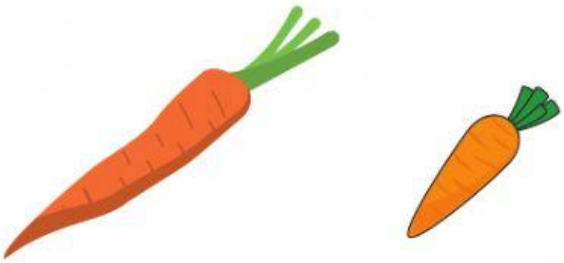

long

6.

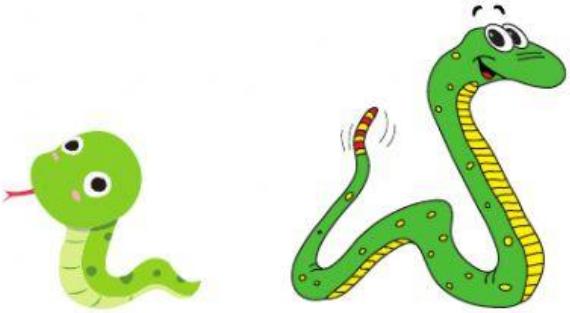

short

LIVEWORKSHEETS