Practice 4 Measuring Mass in Kilograms

1. Fill in the blanks.

more than	less than	as heavy as
parcel	cake	pear

(a)

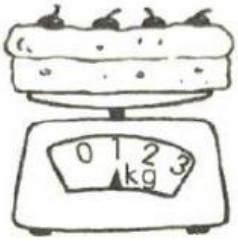

The cake is as heavy as 1 kg.

(b)

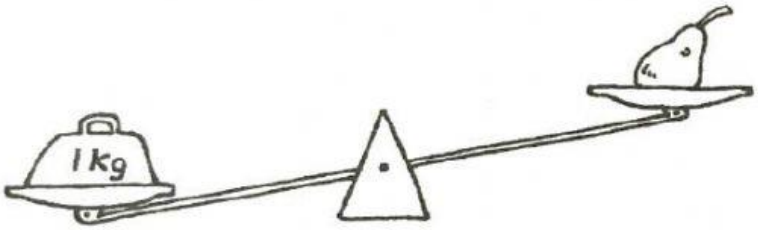

The mass of the pear is less than 1 kg.

(c)

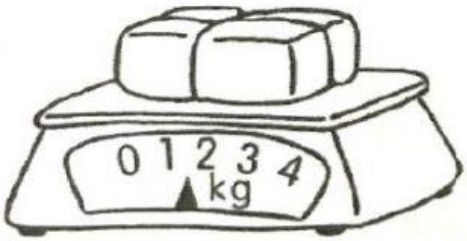

The mass of the parcel is more than 1 kg.

(d) The pear is the lightest.

(e) The parcel is the heaviest.

LIVEWORKSHEETS

2. Read the scales and fill in the blanks.

(a)

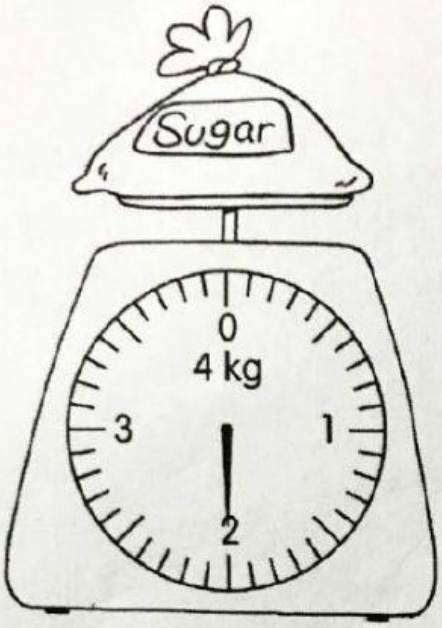

2 kg

(b)

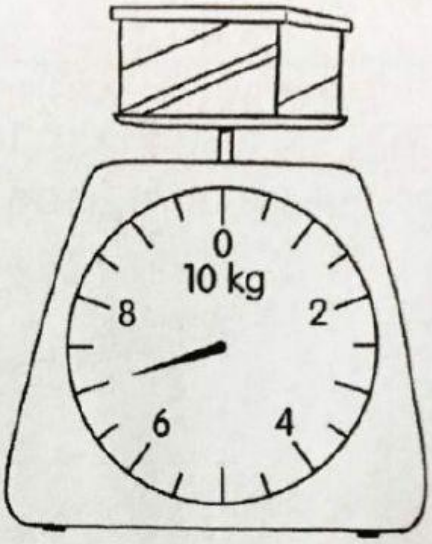

7 kg

(c)

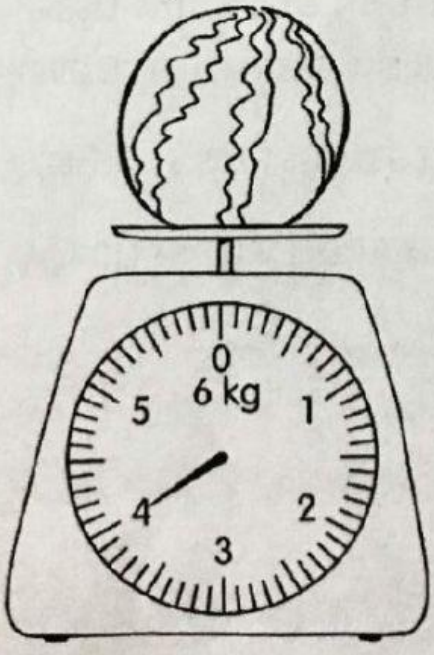

4 kg

(d)

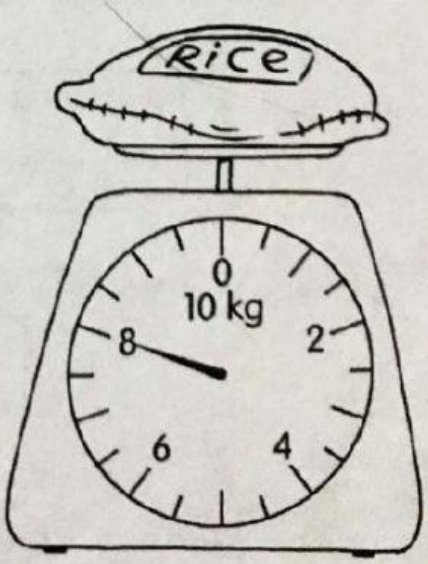

8 kg

LIVEWORKSHEETS