Mathematics – Grade1

Shapes

Exercise 1. Listen and repeat

Click on the speaker to listen and then click on the microphone to repeat.

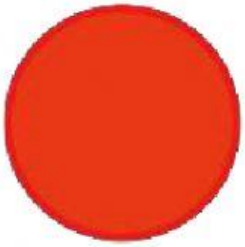 Circle	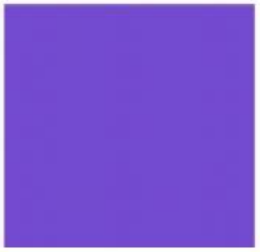 Square
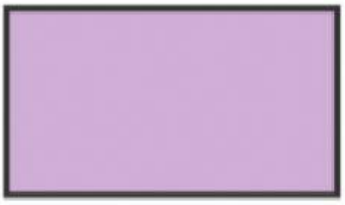 Rectangle	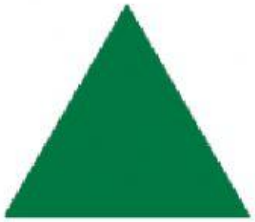 Triangle

LIVEWORKSHEETS

Exercise 2: Look and Match

Triangle

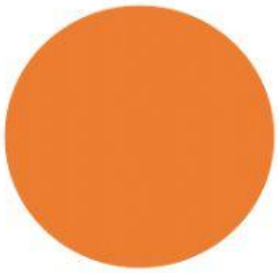

Reactangle

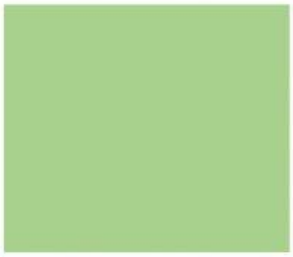

Circle

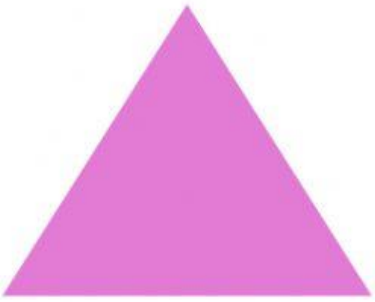

Square

LIVEWORKSHEETS

Exercise 3:

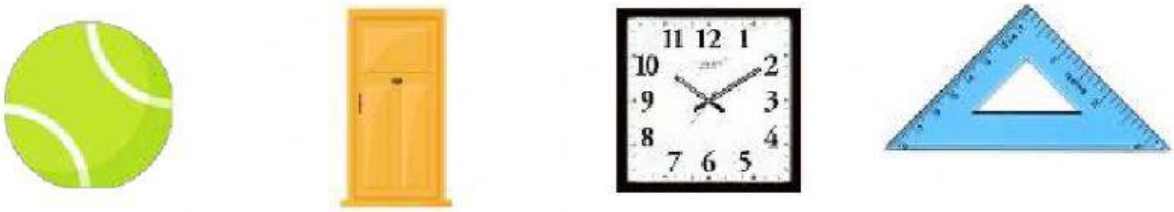

Drag and drop the objects.

Rectangle	Triangle	Circle	Square

Exercise 4:

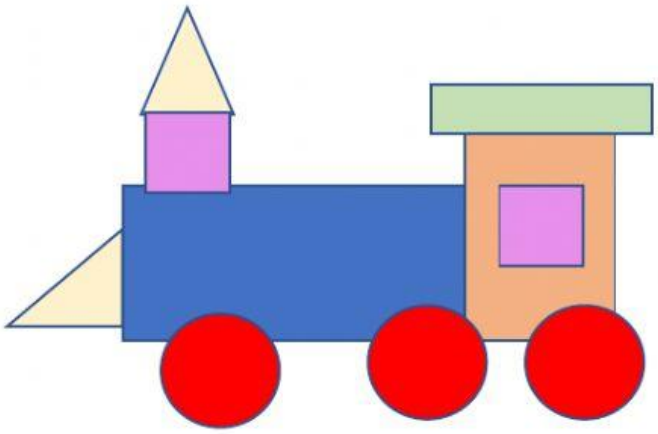

Look at the picture and count

1. How many **triangles** 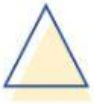 are there? Answer .....

2. How many **circles** 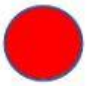 are there? Answer .....

3. How amny **squares** 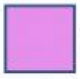 are there? Answer .....

LIVEWORKSHEETS