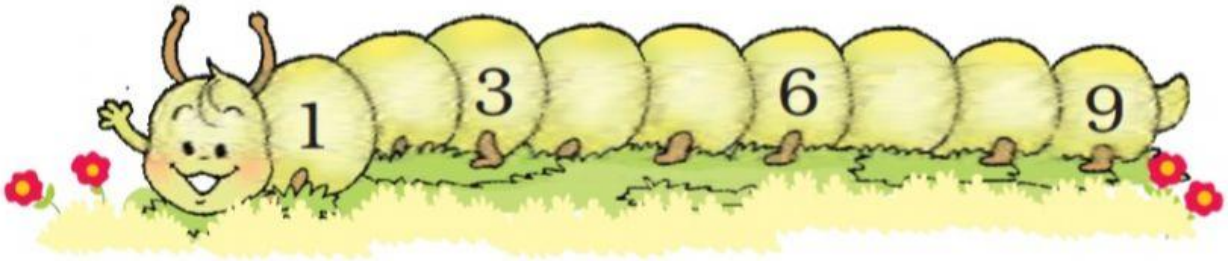

Write the missing number.

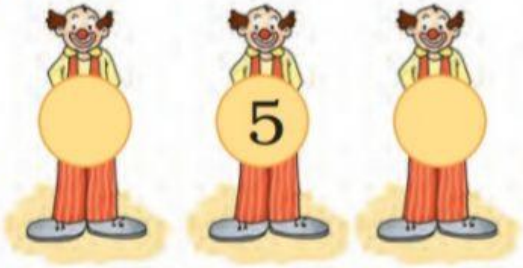

What comes before and after 5?

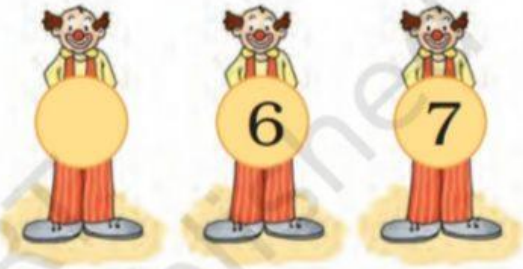

What comes before 6?

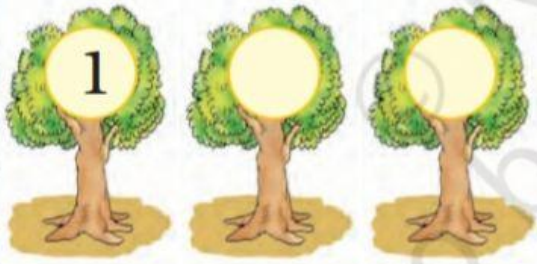

What comes after 1?

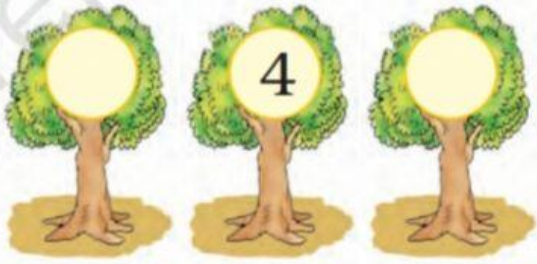

What comes before and after 4?

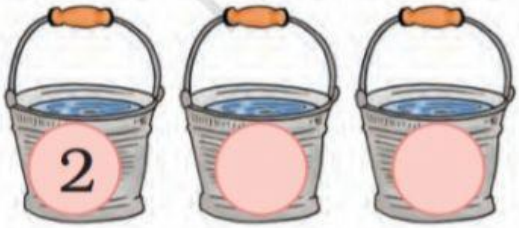

What are the next numbers?

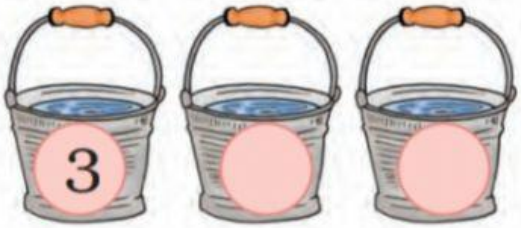

What are the next numbers?

© NCERT not to be republished
LIVEWORKSHEETS