Fill in the blanks.

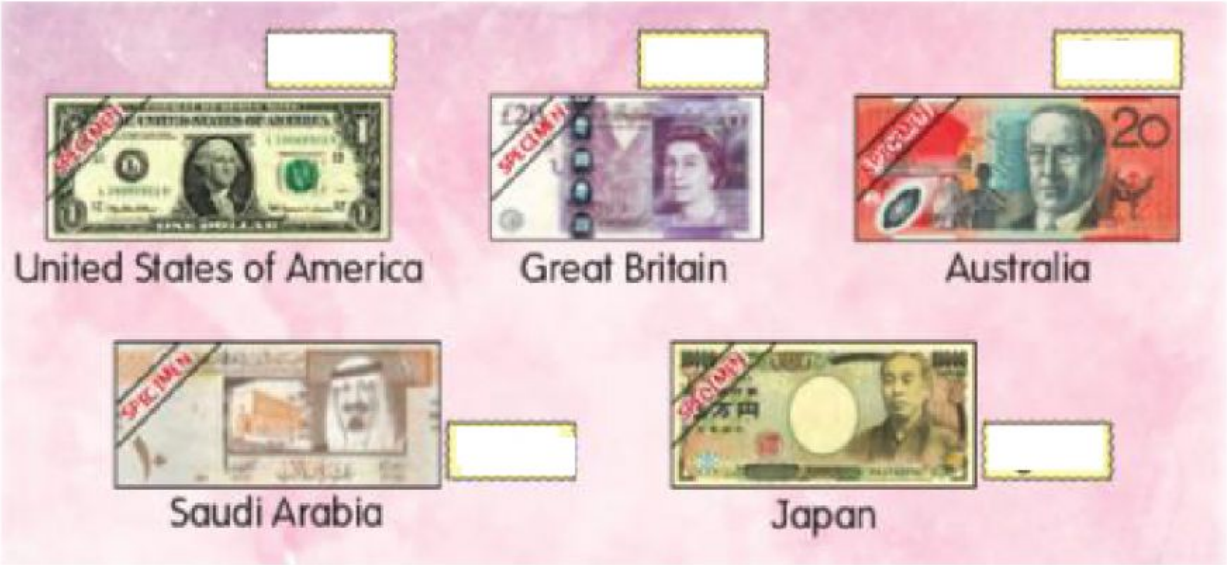

1 What is the currency of the following countries?

a Malaysia b Philippines c Brunei d Myanmar

2 Complete these.

a The currency of Vietnam is _____.

b _____ currency is rupiah.

c Baht is _____ currency.

d _____ is Japanese currency.

e _____ currency is dollar.

3 What is the name of the country and its currency as shown below?

a 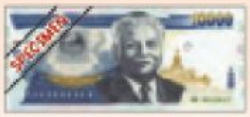

b 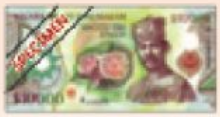

c 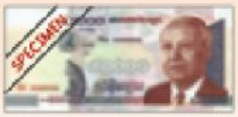

LIVEWORKSHEETS