LATIHAN MATEMATIKA
MENENTUKAN NILAI PECAHAN

Nama : **Kelas/No: /**

Tentukan nilai pecahan dari bagian yang diberi warna!

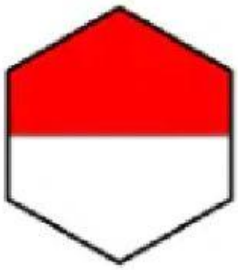

—

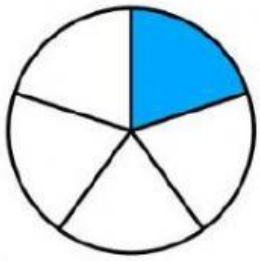

—

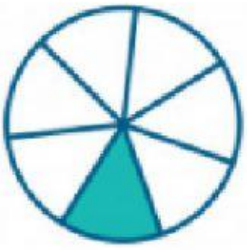

—

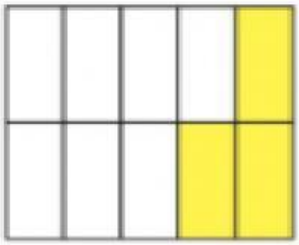

—

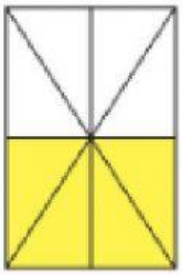

—

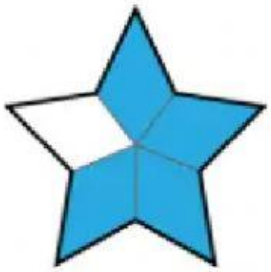

—

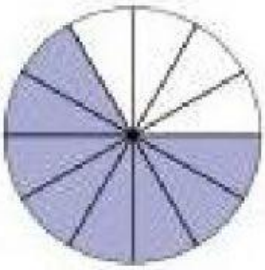

—

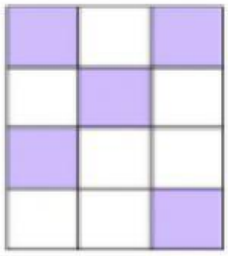

—

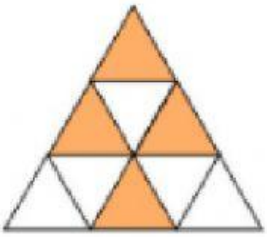

—

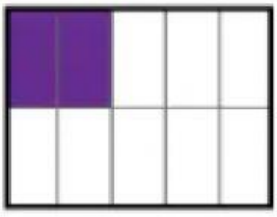

—

LIVEWORKSHEETS