TELLING THE TIME - QUARTER TO SHEET 2

Write the correct digital time underneath each clock. The first one has been done for you.

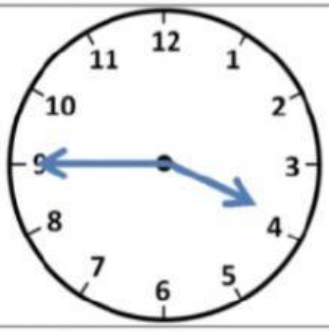	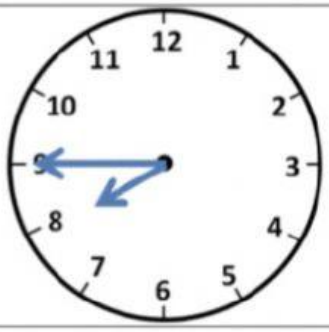	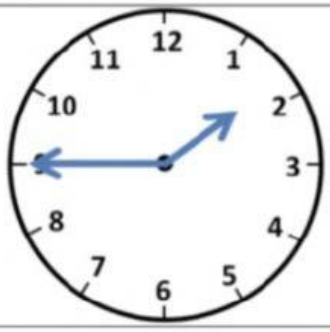
3:45		
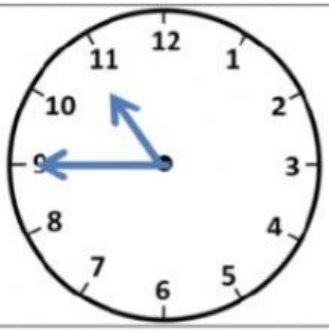	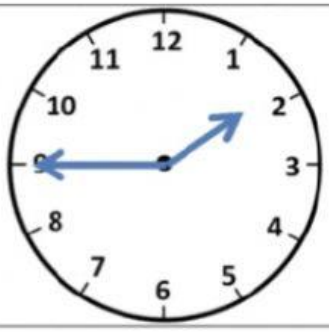	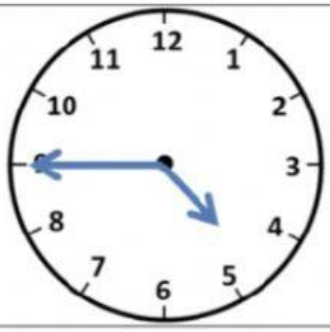
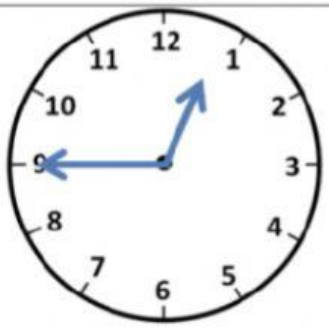	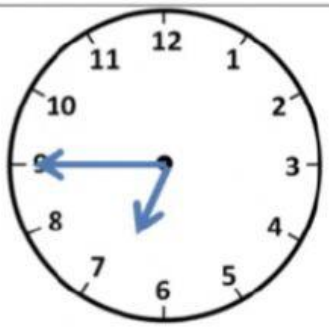	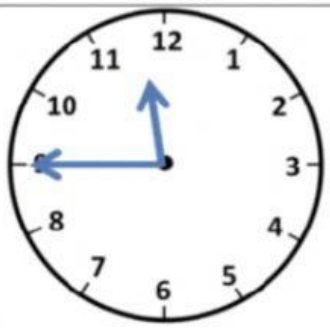

LIVEWORKSHEETS