TELLING THE TIME - QUARTER PAST SHEET 1

Write the correct time underneath each clock. The first one has been done for you.

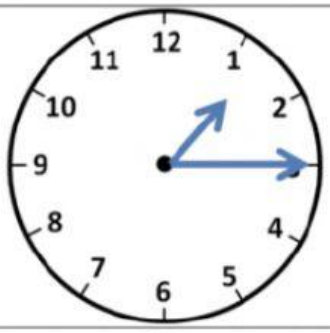	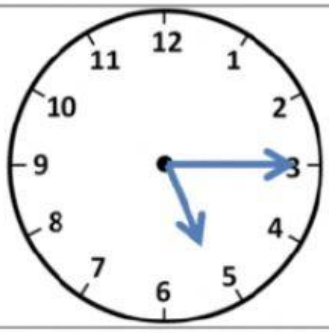	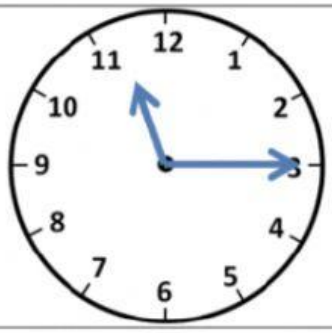
Quarter past 1	Quarter past ___	Quarter past ___
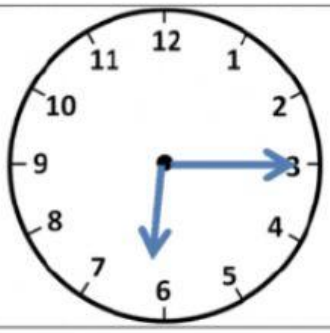	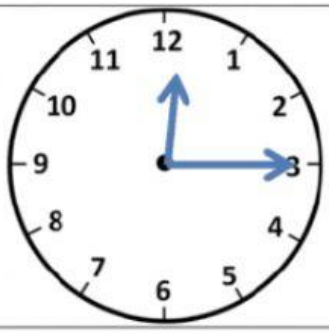	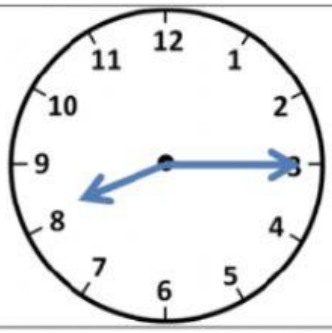
Quarter past ___	Quarter past ___	Quarter past ___
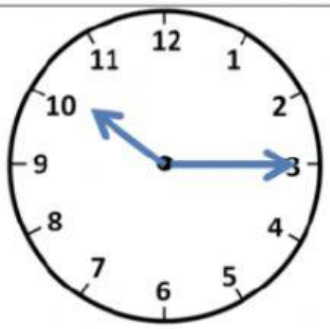	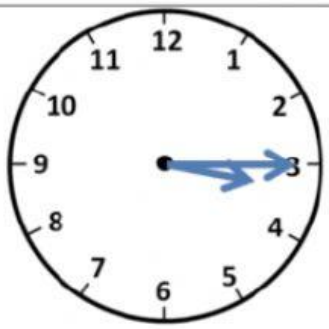	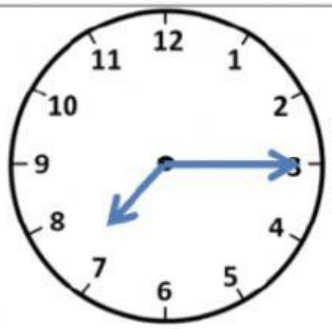
Quarter past ___	Quarter past ___	Quarter past ___

LIVEWORKSHEETS