Numeracy (Long and Short)

Listen to each question. Choose the correct answer.

1.	Which is longer? 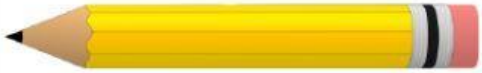 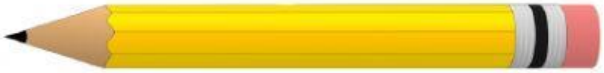
2.	Which is longer? 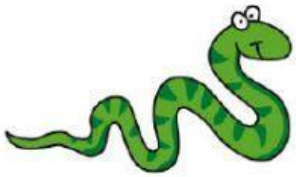 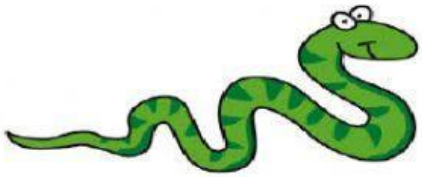
3.	Which is shorter? 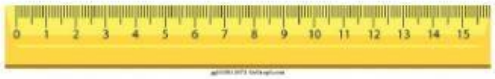 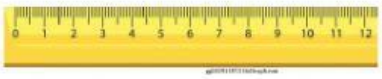
4.	Which is shorter? 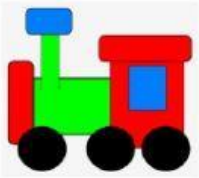 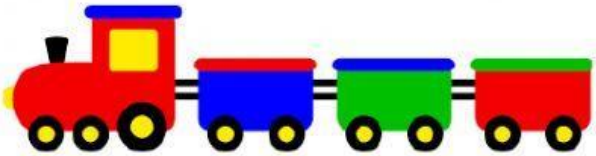
5.	Which is longer? 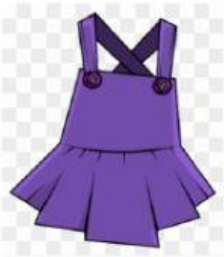 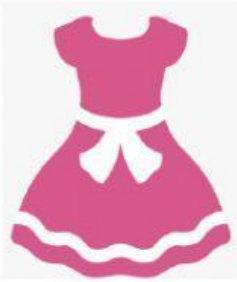
6.	Which is shorter? 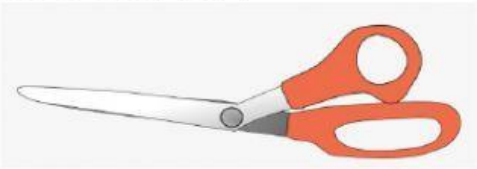 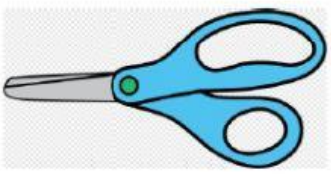

LIVEWORKSHEETS