What fraction does the colored part show?

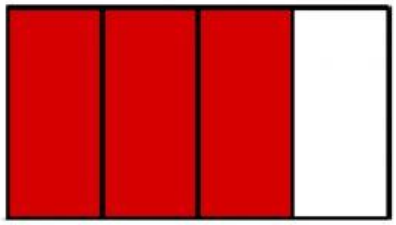

$\frac{3}{4}$

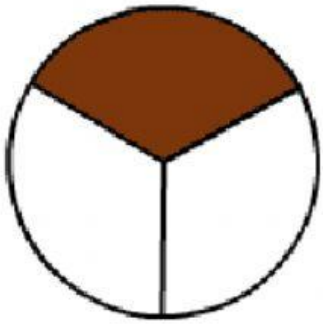

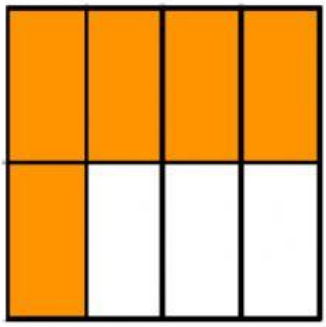

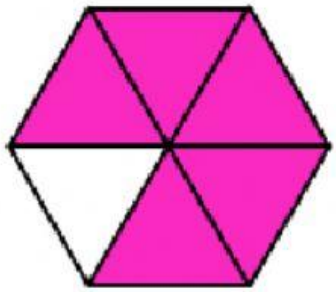

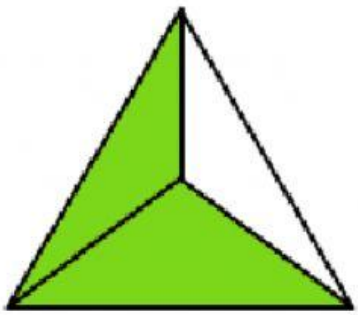

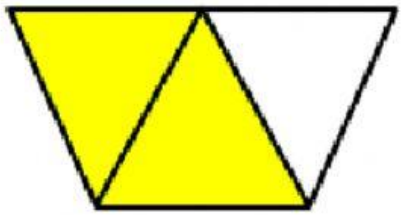

LIVEWORKSHEETS