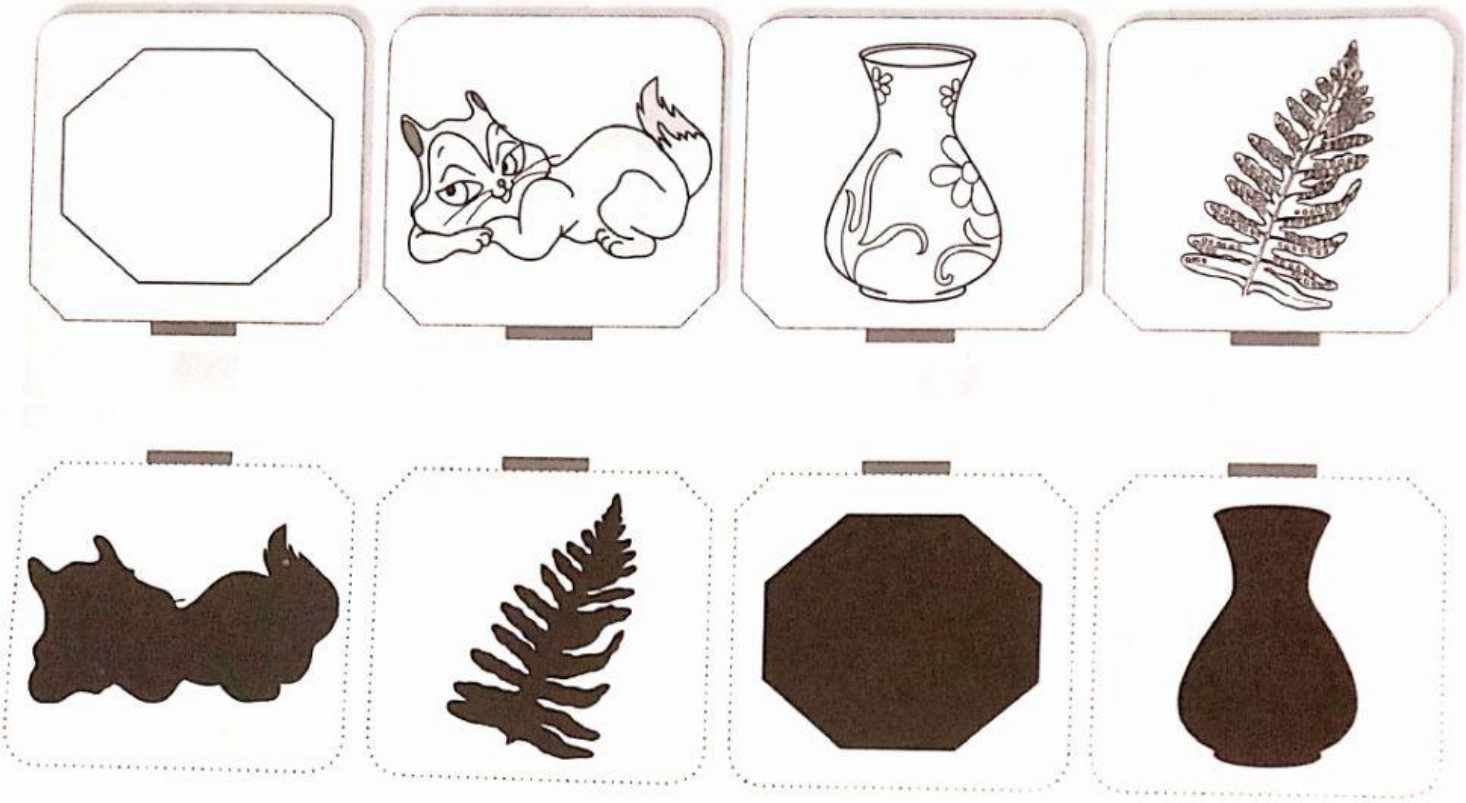

F Match each object to its shadow.

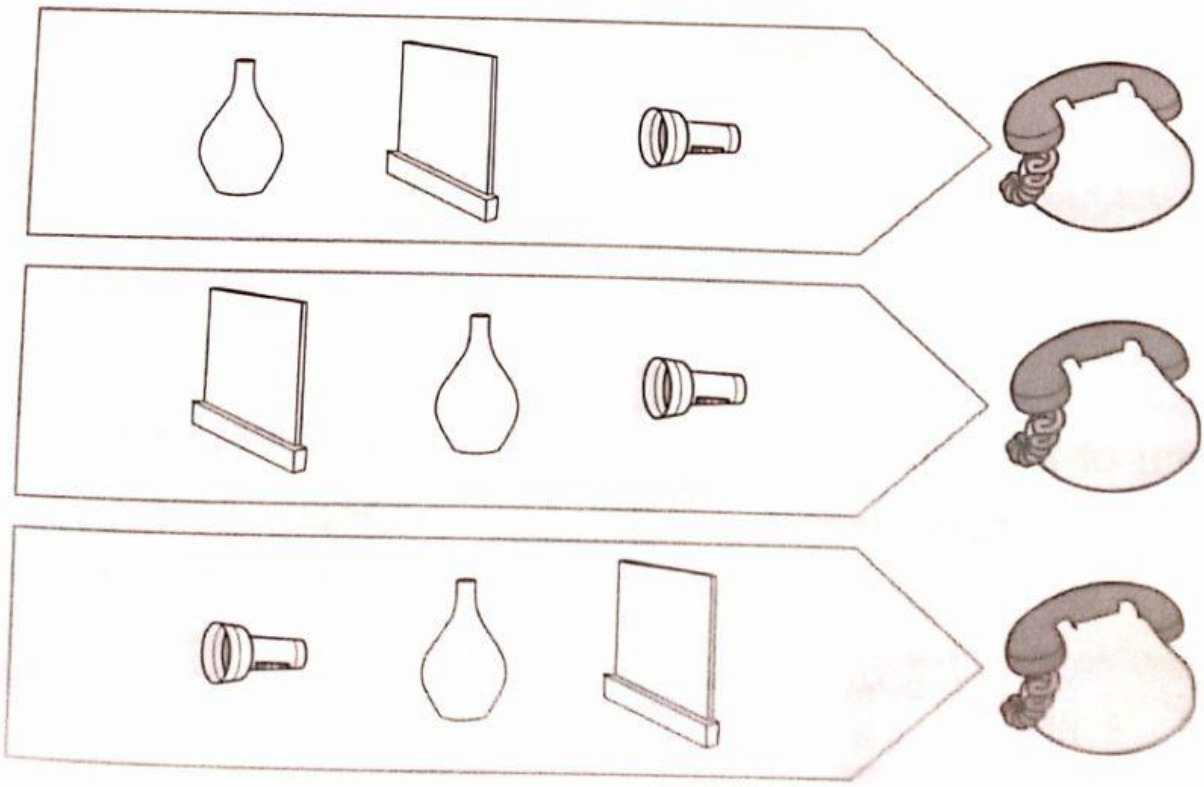

G Which of the following can create the shadow of the vase when the torch is switched on? Mark (✓) for the situation that can create the shadow. LS 6.1.3 HOTS Evaluating PL 2

LS 6.1.3 Explain how shadow is formed by carrying out activities

LIVEWORKSHEETS